Count and Color

Name_____

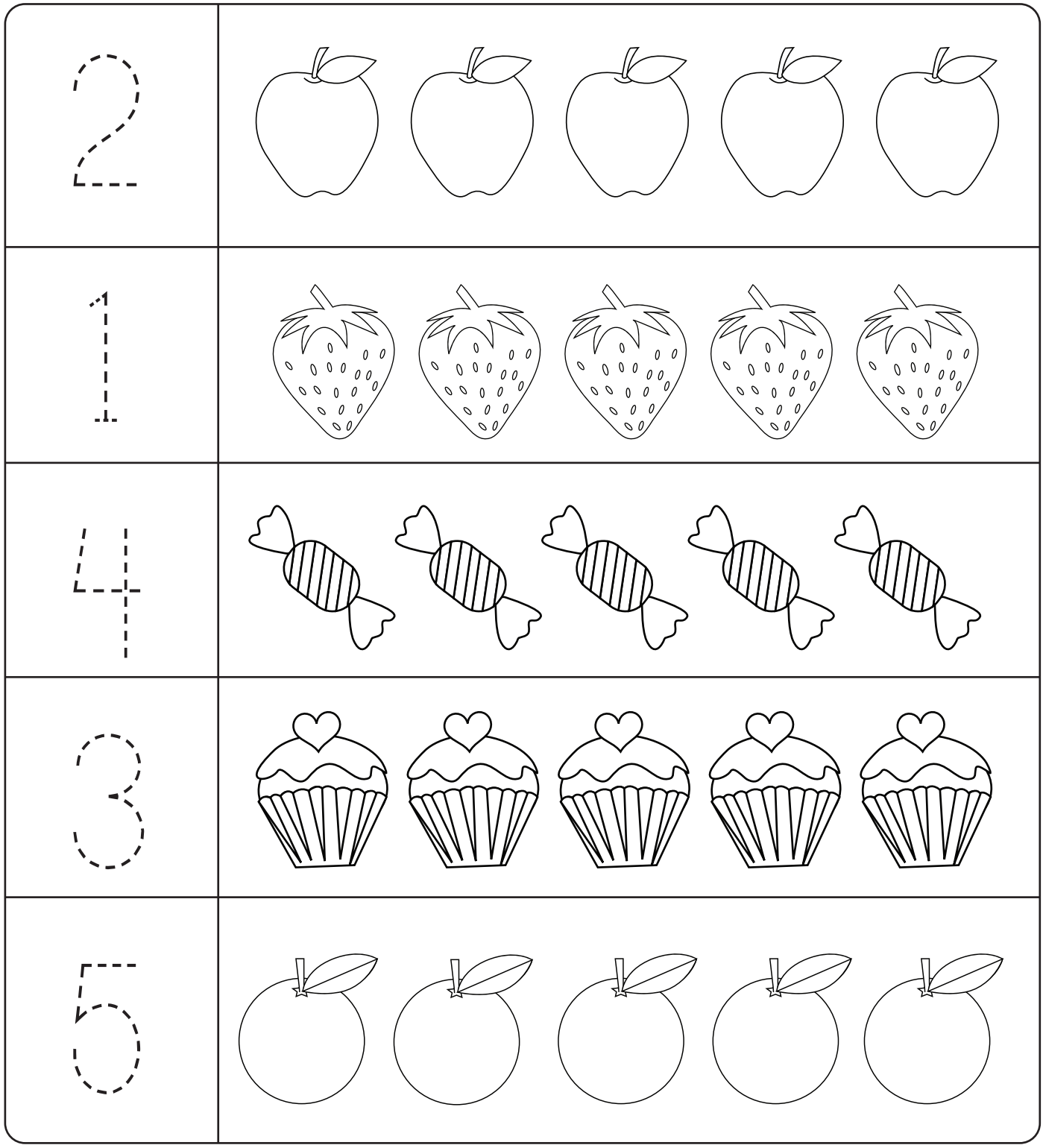

Trace the numbers.
Color the same amount of images as the number on the left in each row.

Count and Color

Name_____

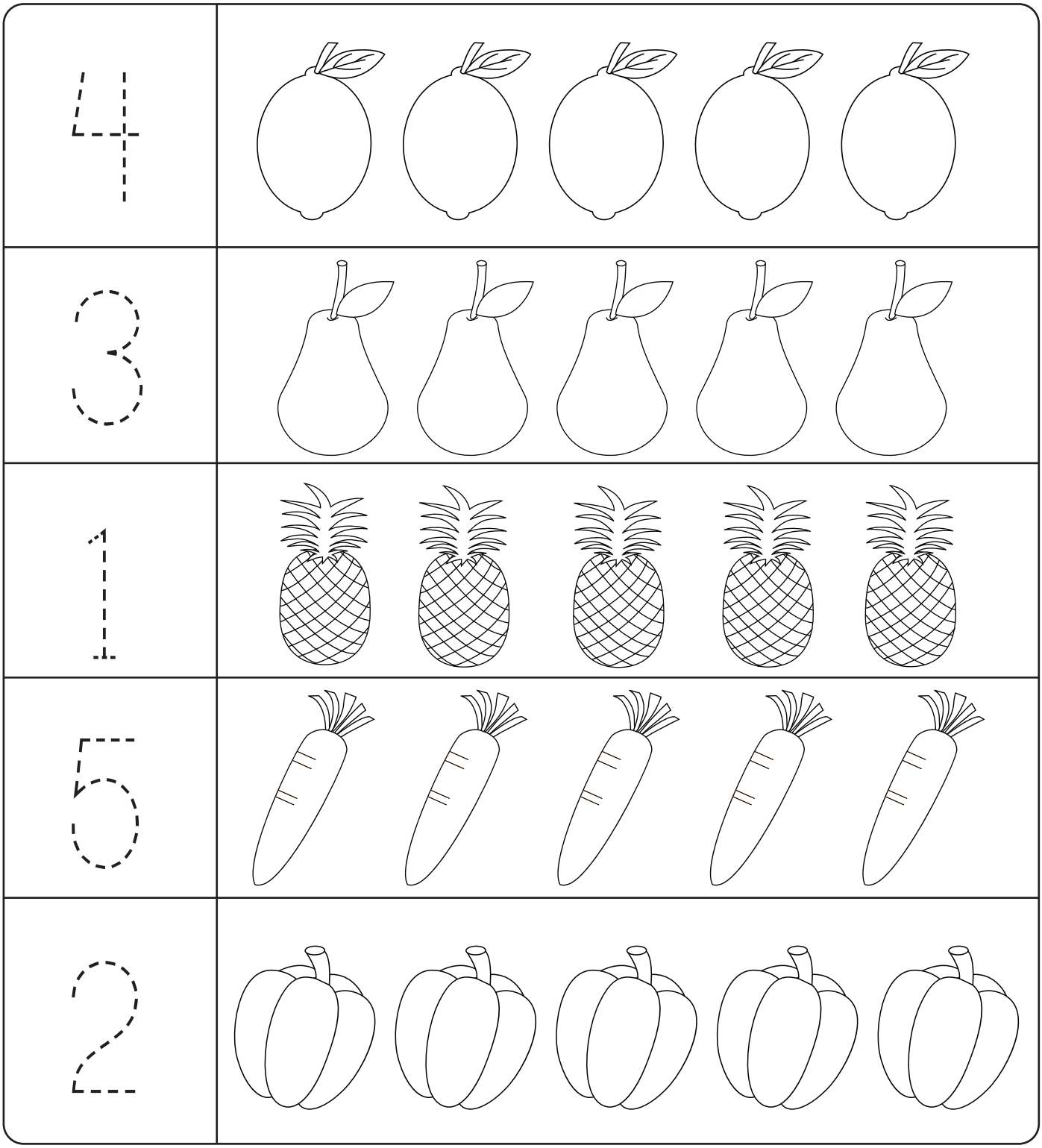

Trace the numbers.

Color the same amount of images as the number on the left in each row.

Count and Color

Name_____

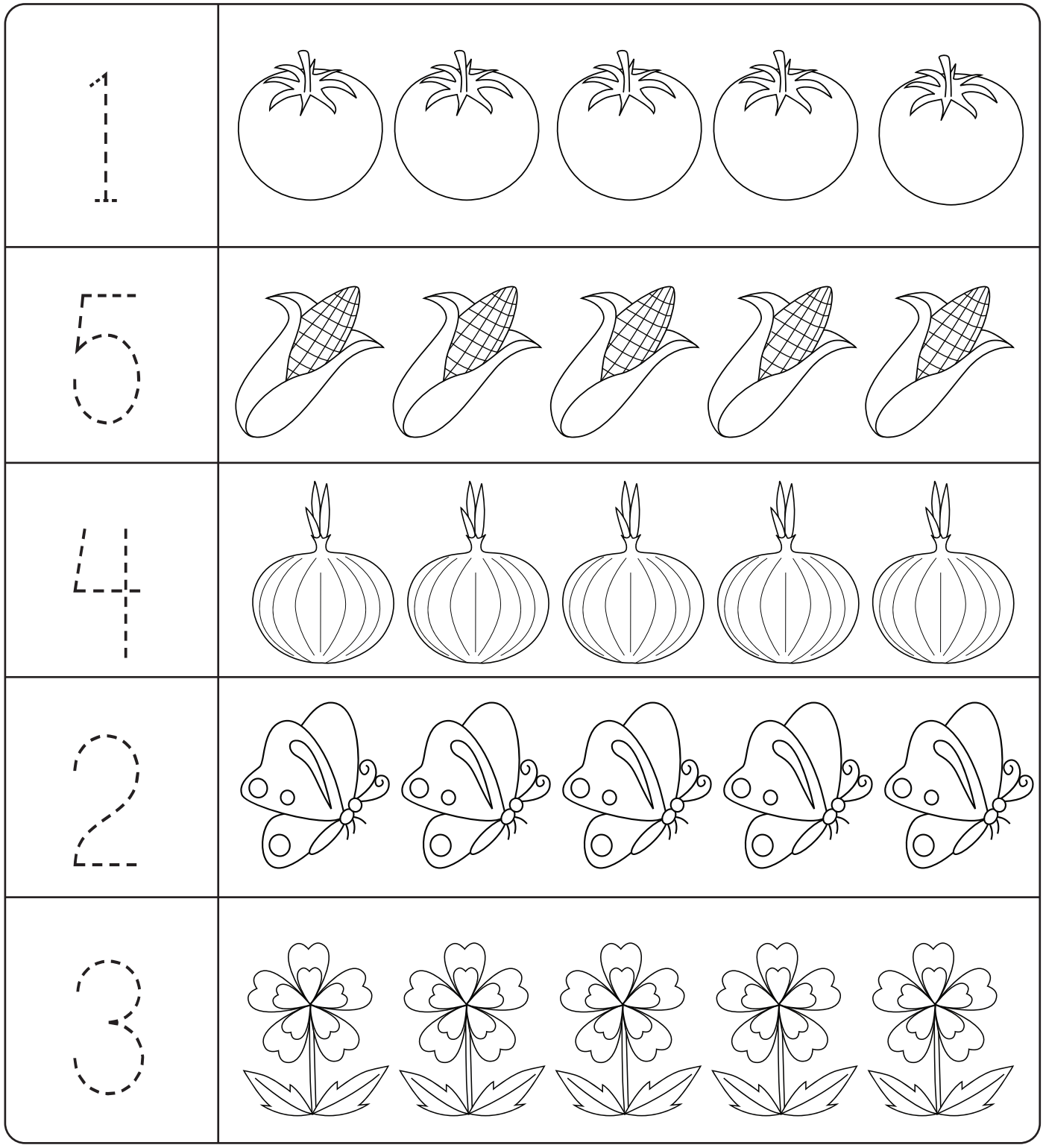

Trace the numbers.

Color the same amount of images as the number on the left in each row.

Count and Color

Name_____

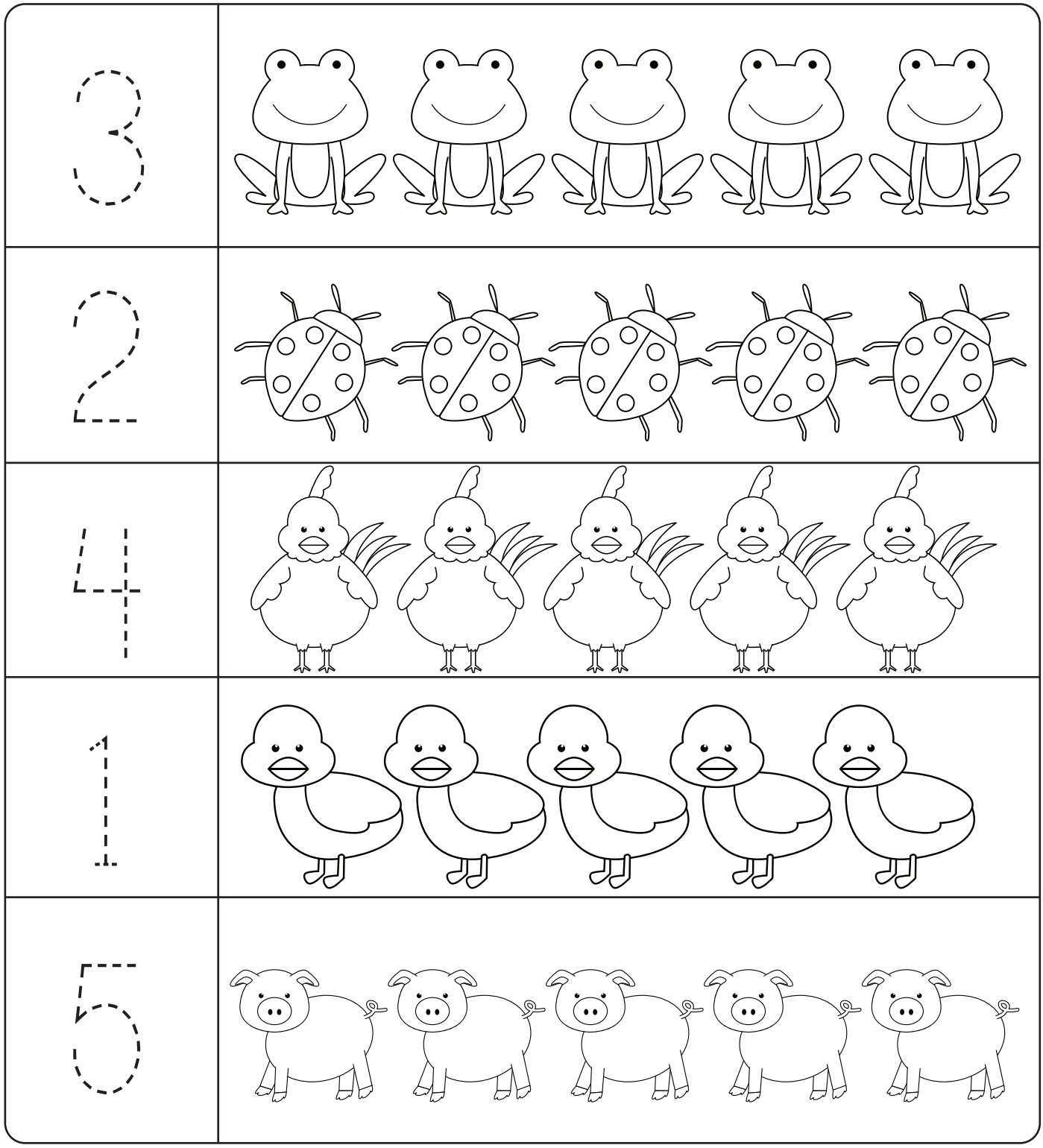

Trace the numbers.

Color the same amount of images as the number on the left in each row.

Count and Color

Name_____

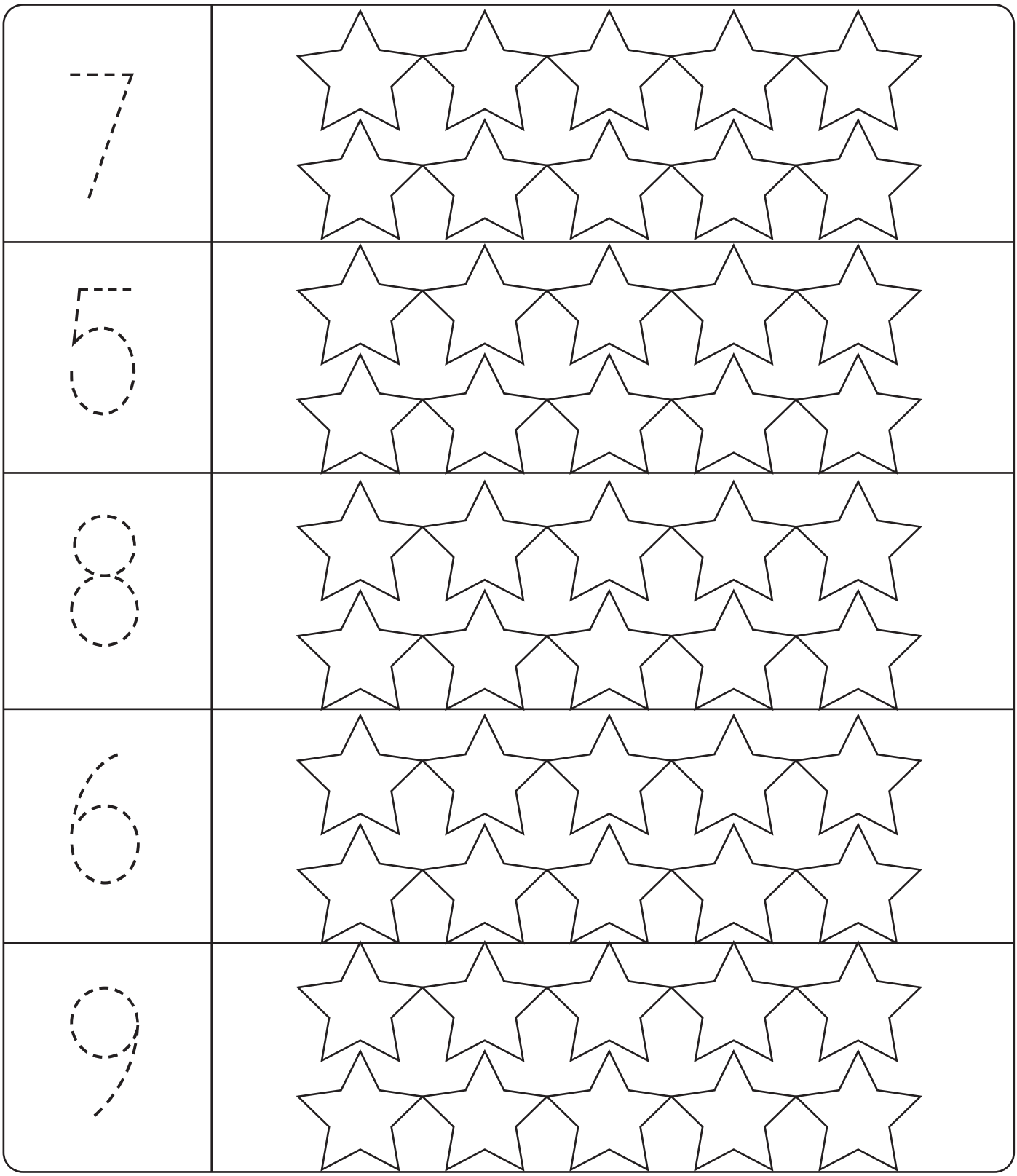

Trace the numbers.

Color the same amount of stars as the number on the left in each row.

Count and Color

Name_____

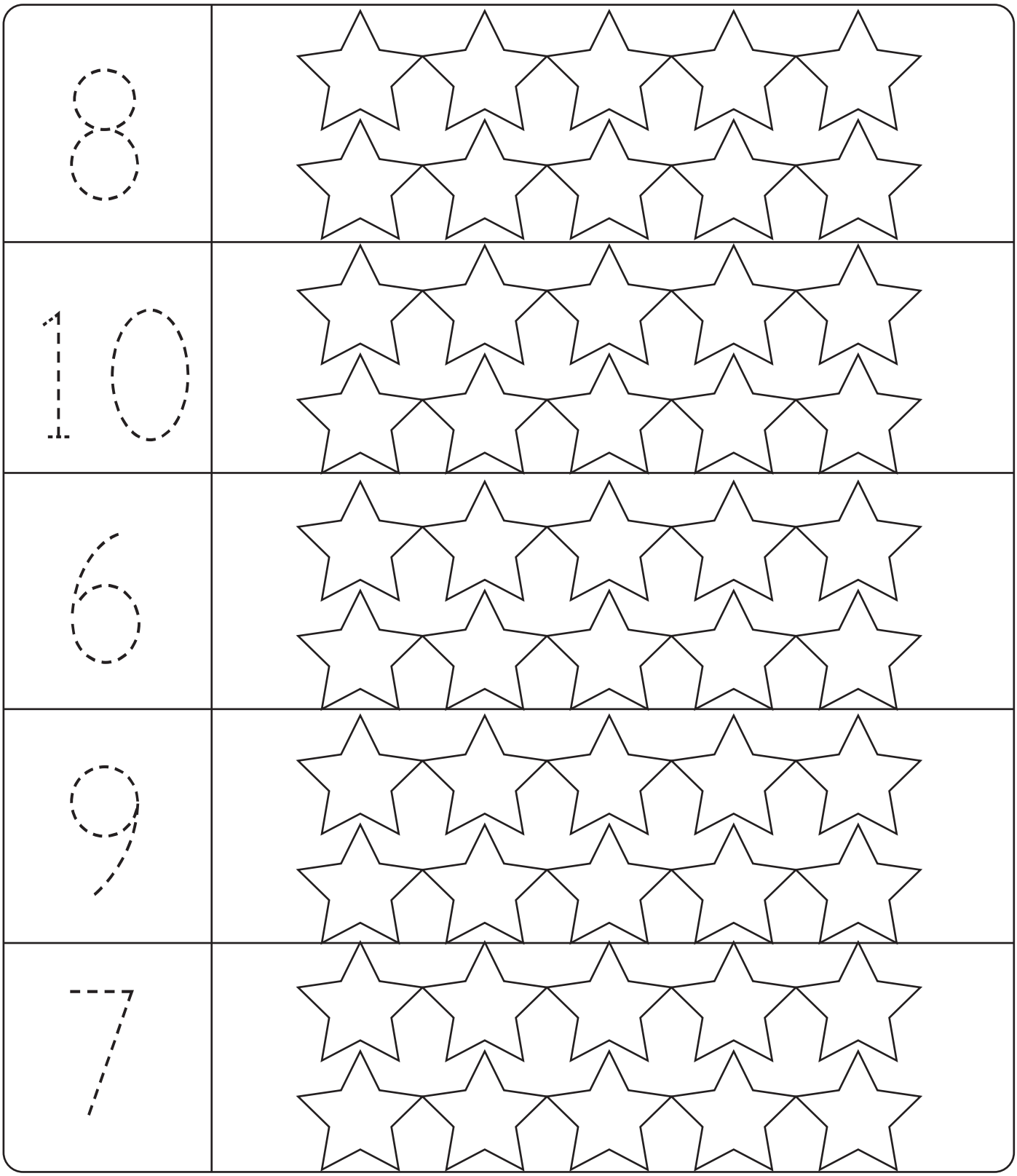

Trace the numbers.

Color the same amount of stars as the number on the left in each row.

Count and Color

Name_____

Trace the numbers.

Color the same amount of stars as the number on the left in each row.

14	
16	
12	
15	
17	

Count and Color

Name_____

Trace the numbers.

Color the same amount of stars as the number on the left in each row.

18	
20	
13	
11	
19	

Count and Color

Name_____

How many butterflies do you see in each box?Color the correct number.

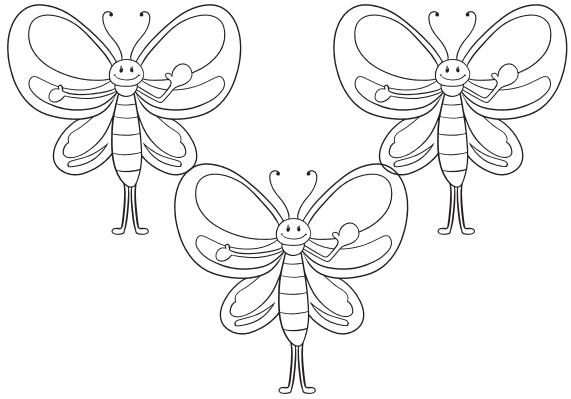

1 2 3

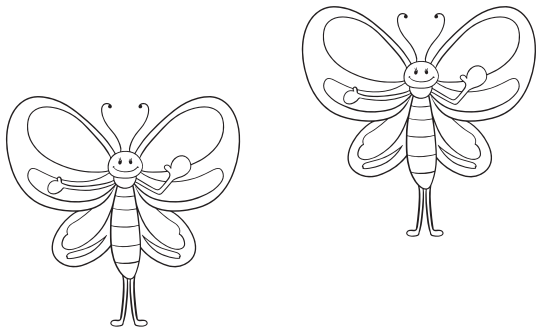

2 3 4

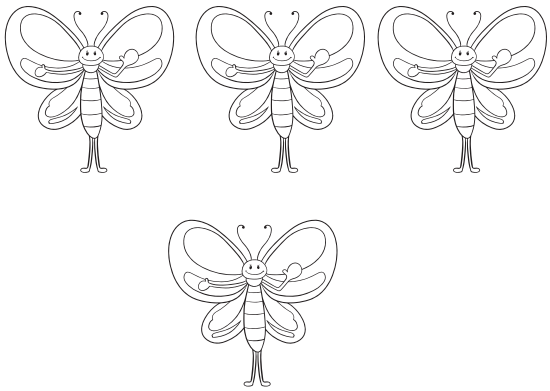

4 5 6

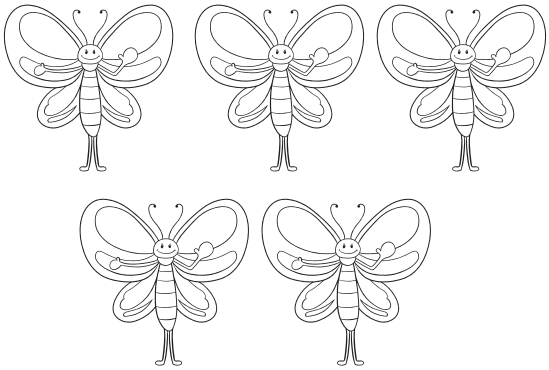

3 4 5

Count and Color

Name_____

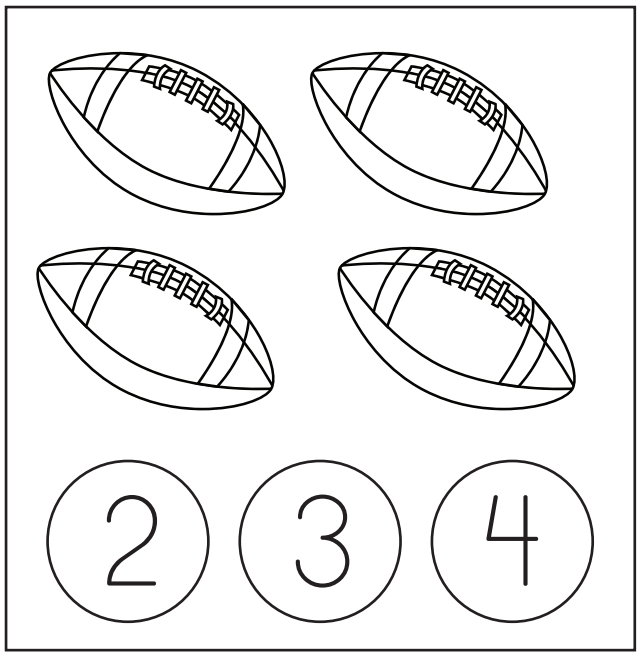

How many footballs do you see in each box?

Color the correct number.

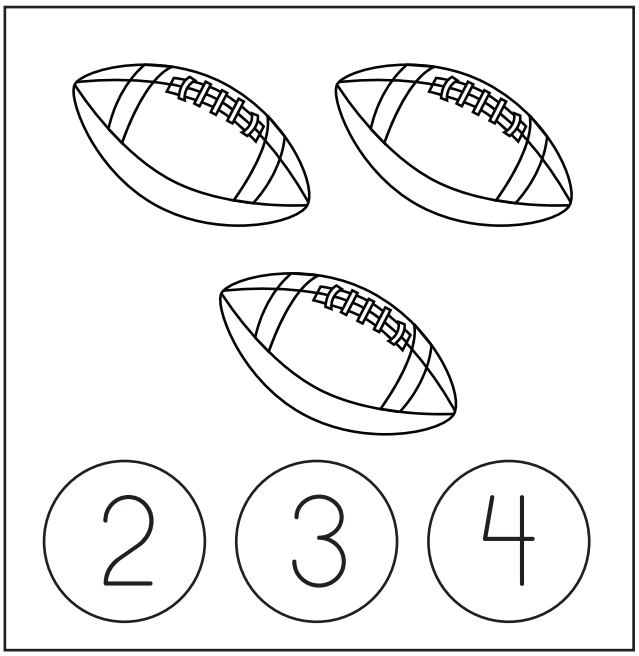

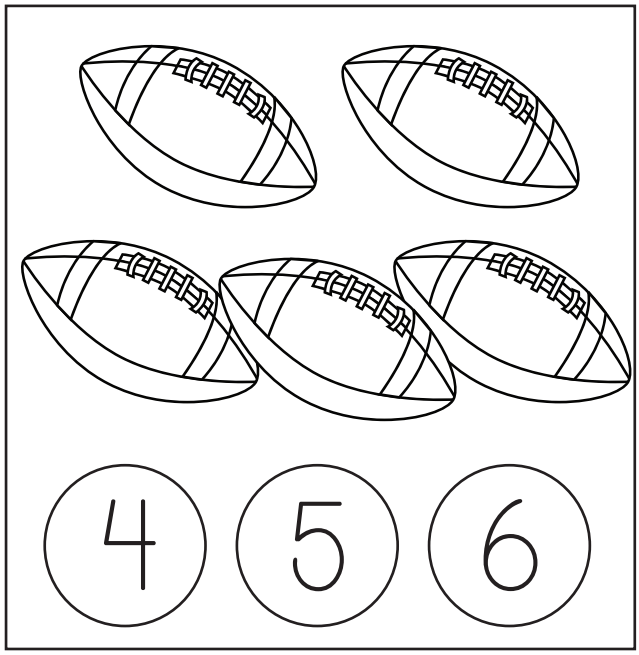

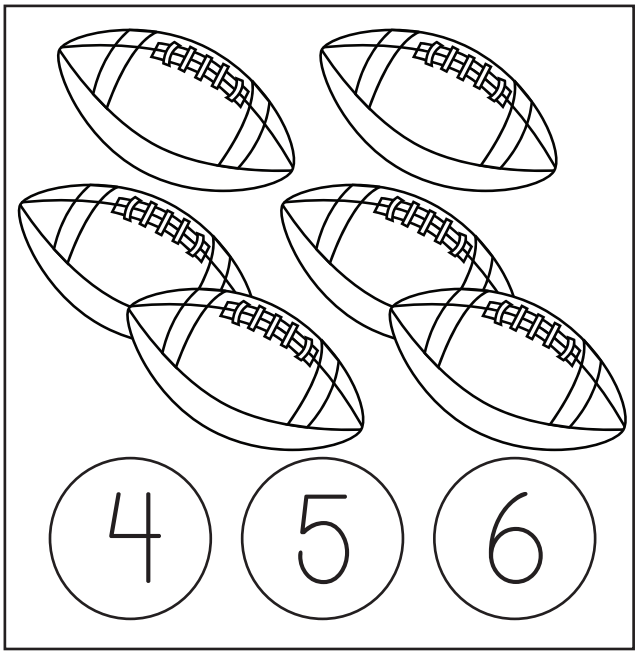

Count and Color

Name_____

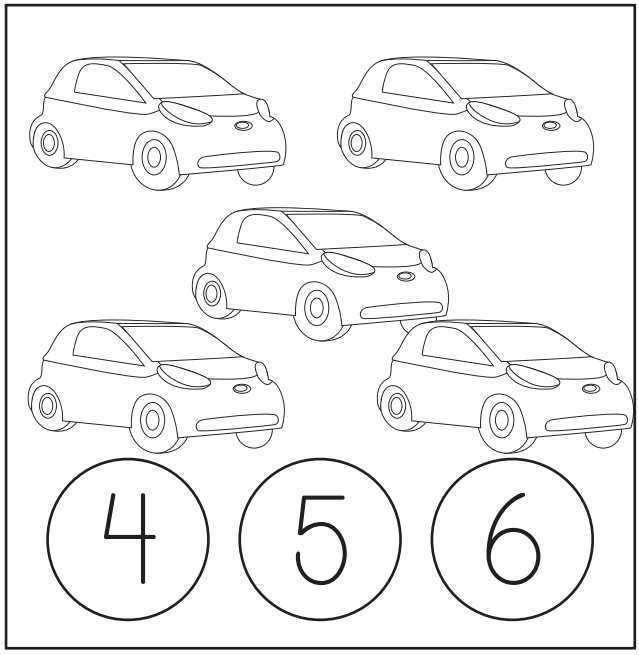

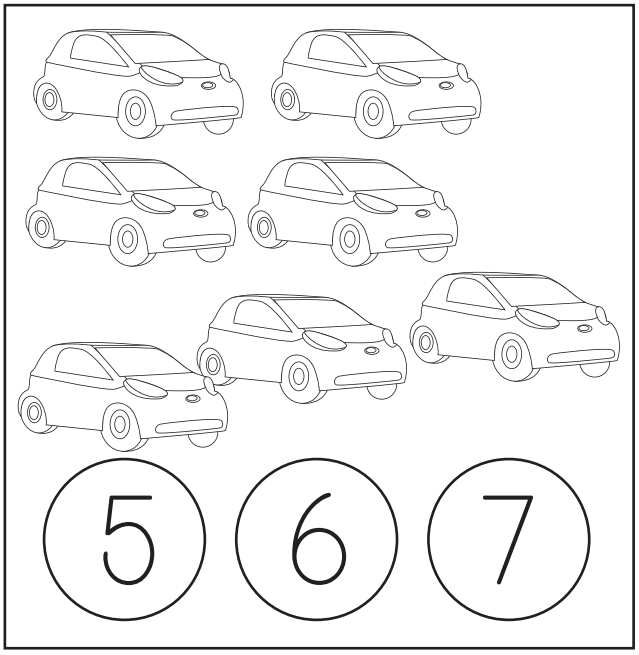

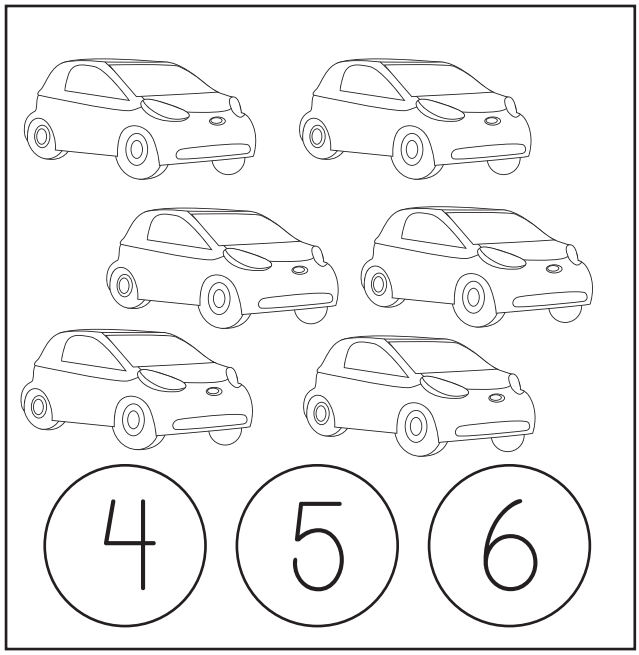

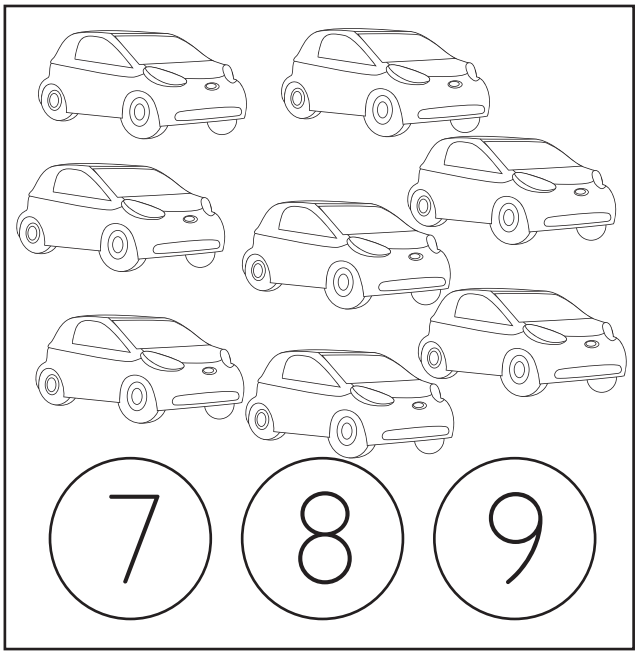

How many cars do you see in each box?

Color the correct number.

Count and Color

Name_____

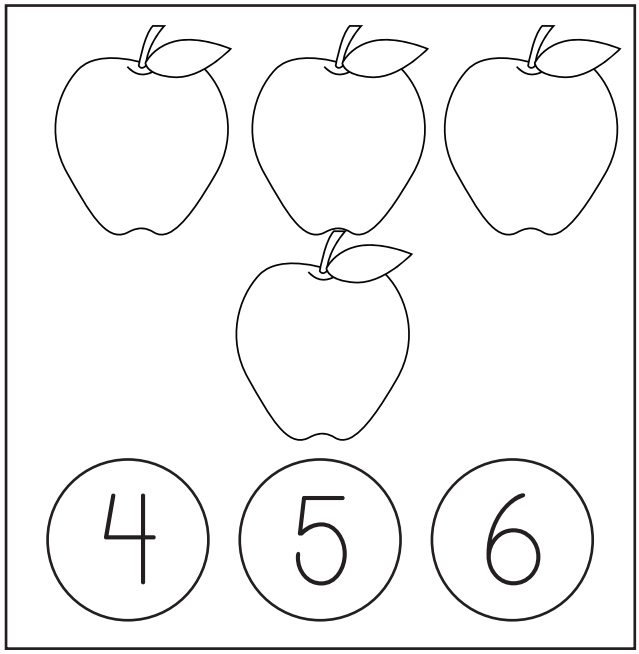

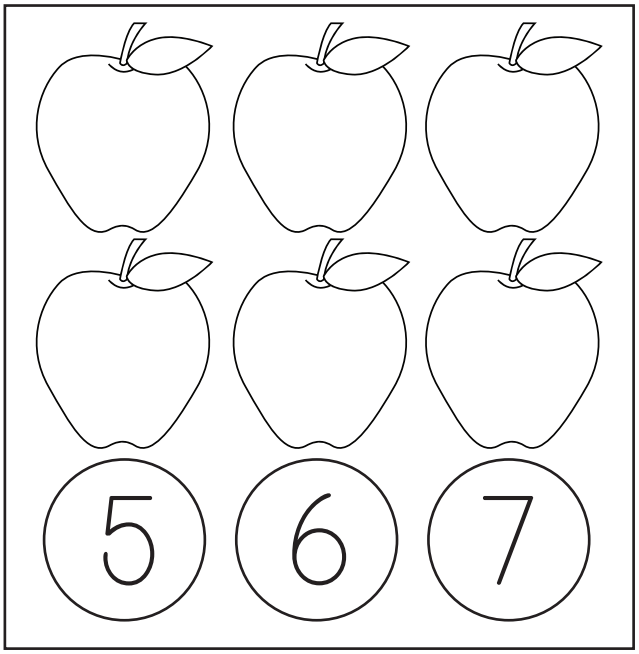

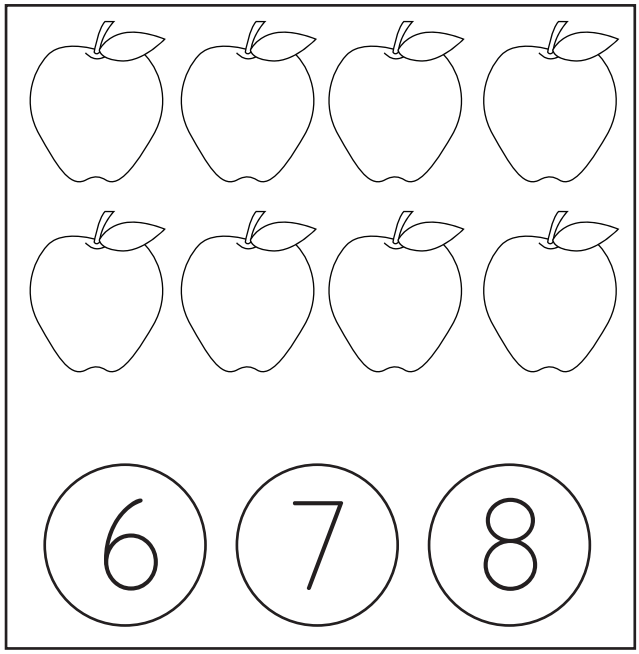

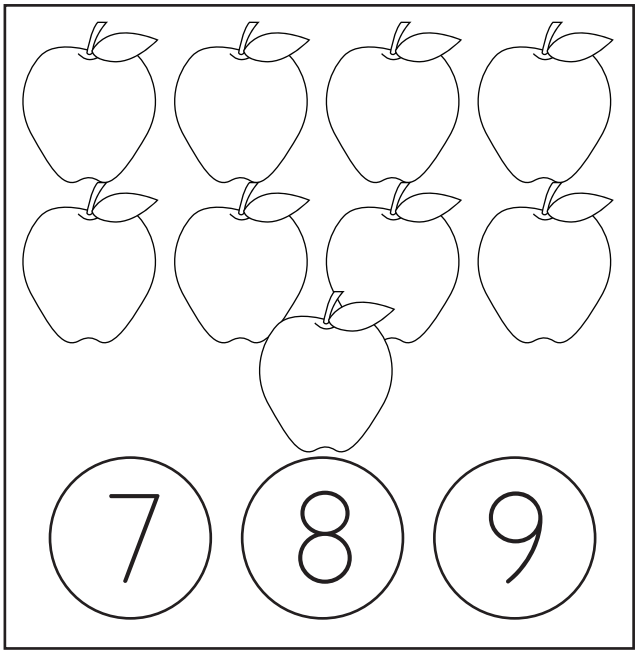

How many apples do you see in each box?

Color the correct number.

Count and Color

Name_____

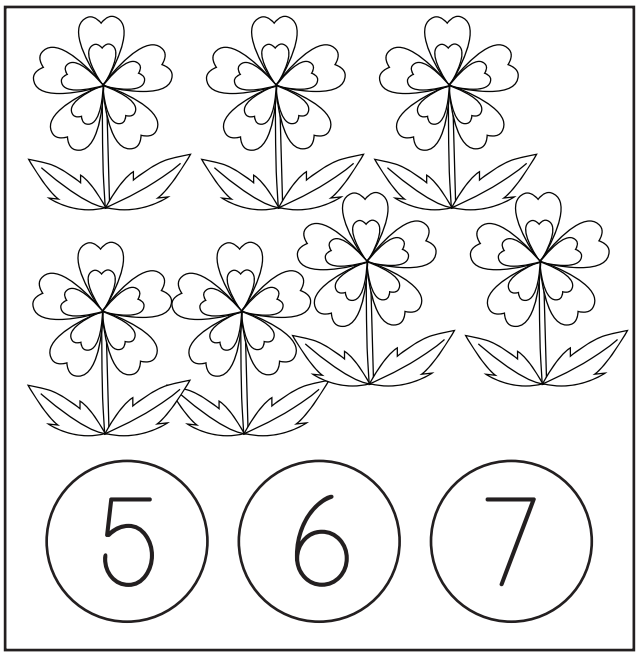

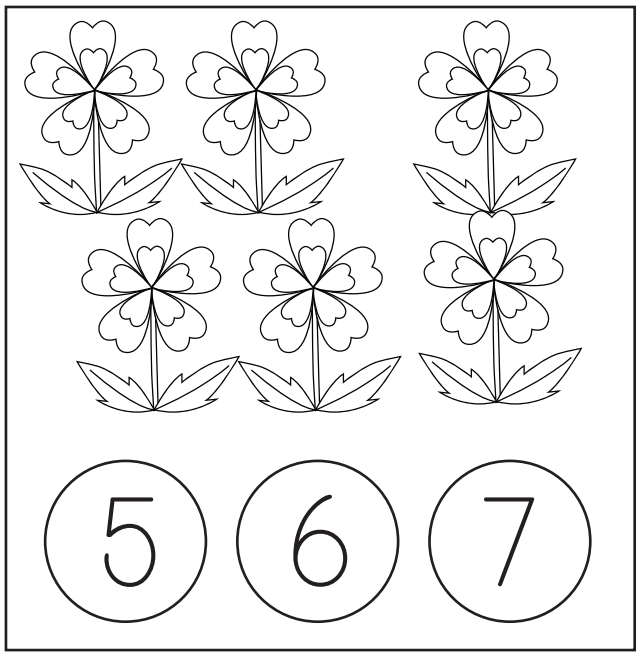

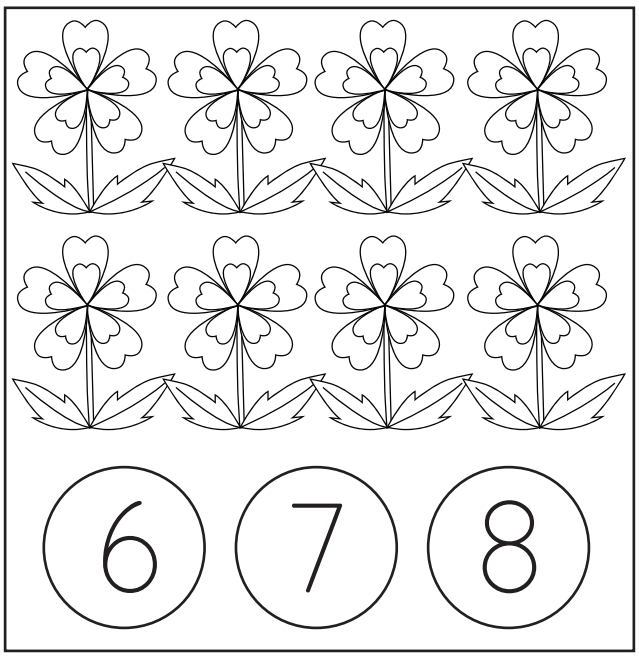

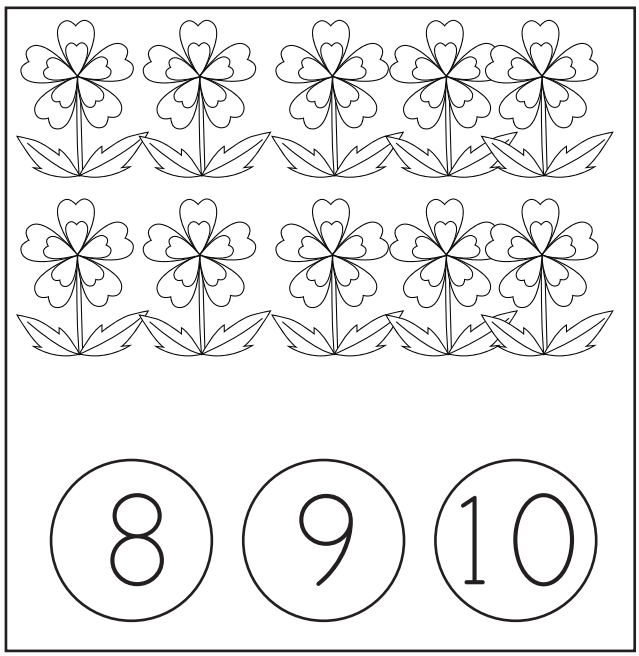

How many flowers do you see in each box?
Color the correct number.

Count and Color

Name_____

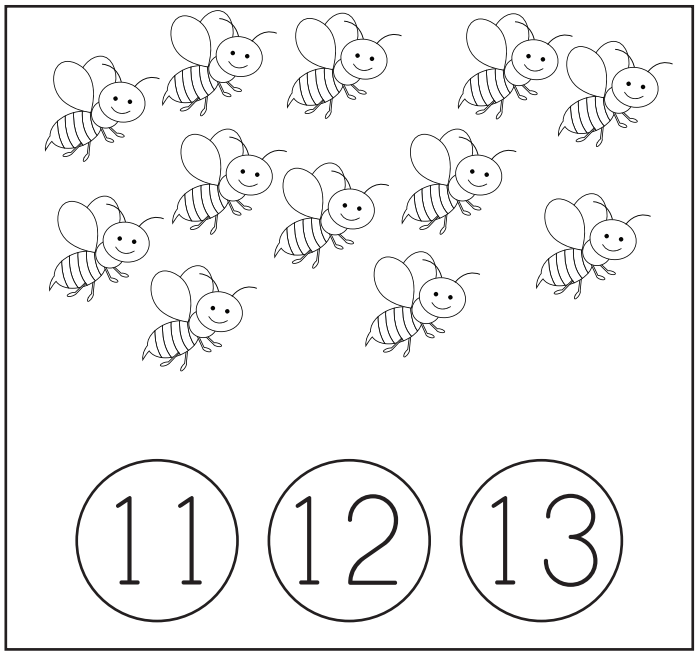

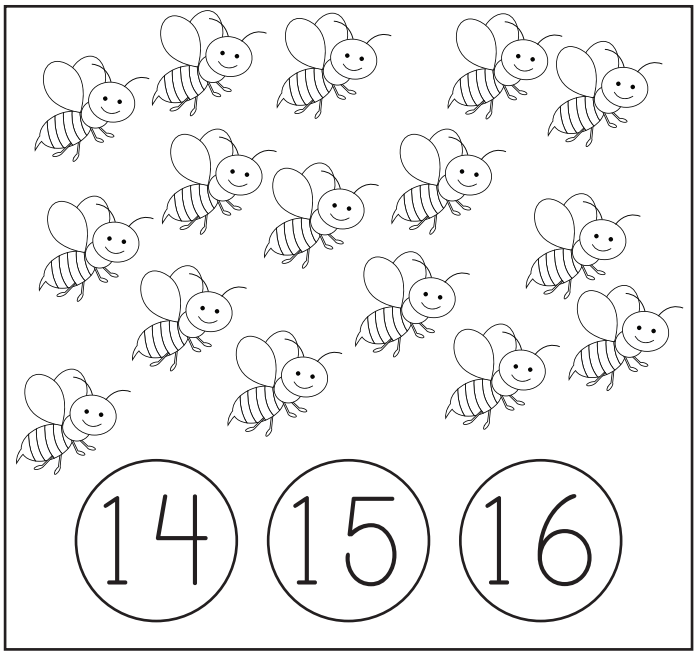

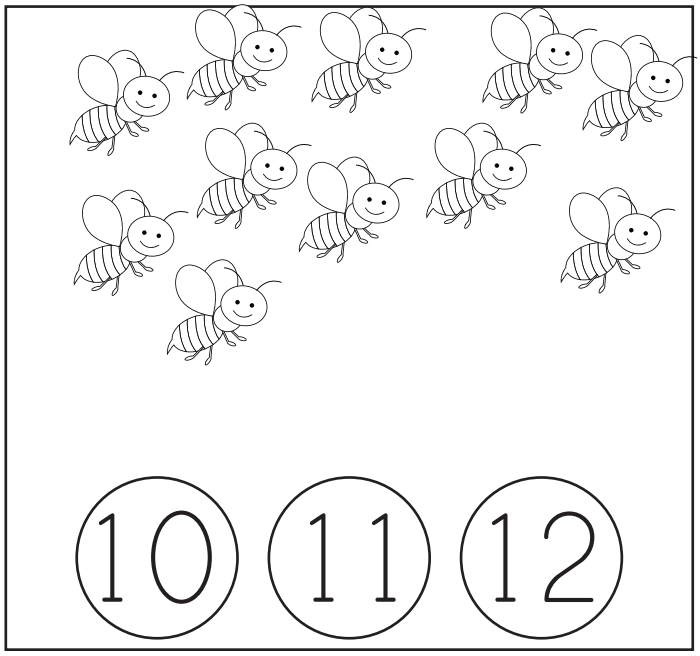

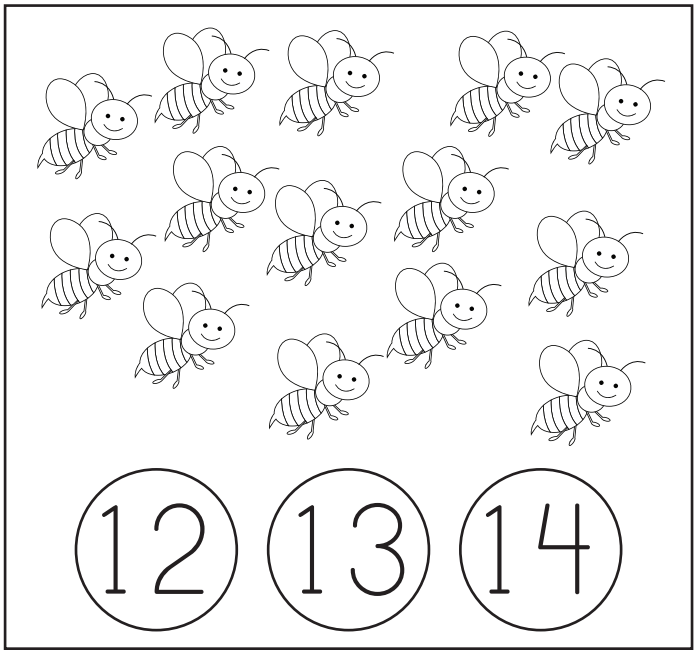

How many bugs do you see in each box?
Color the correct number.

Count and Color

Name_____

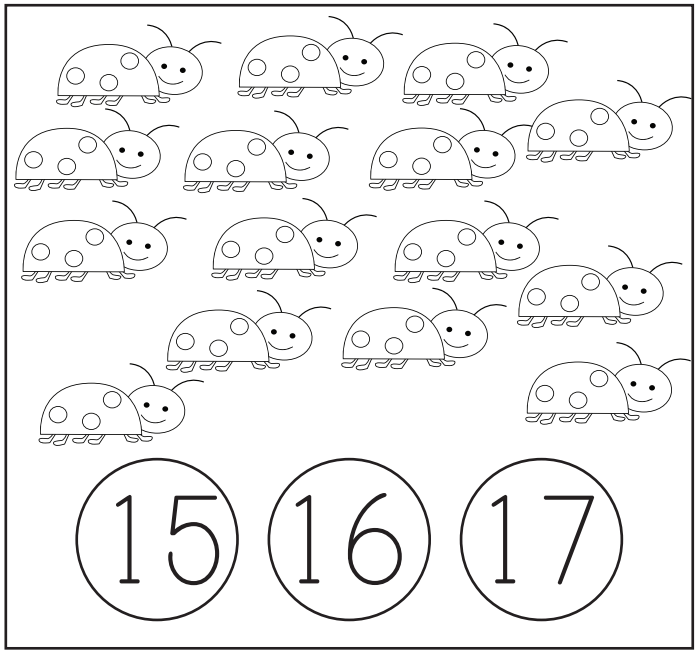

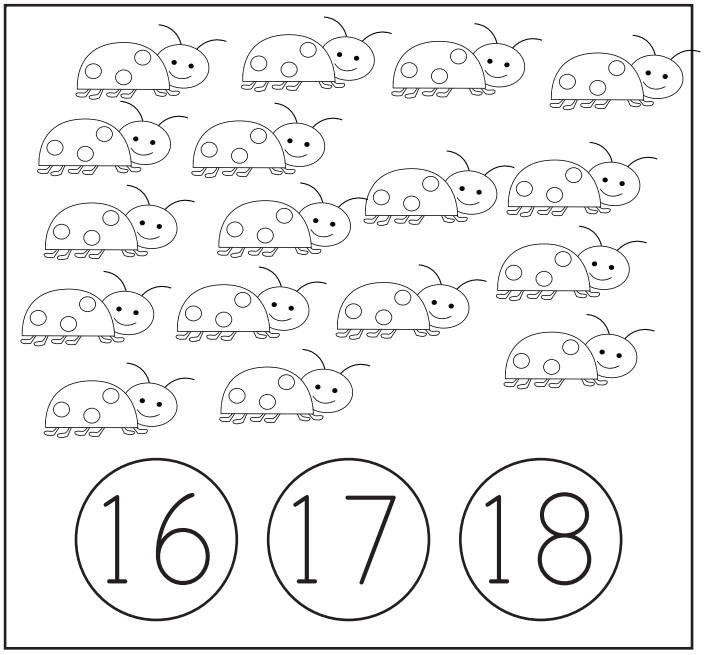

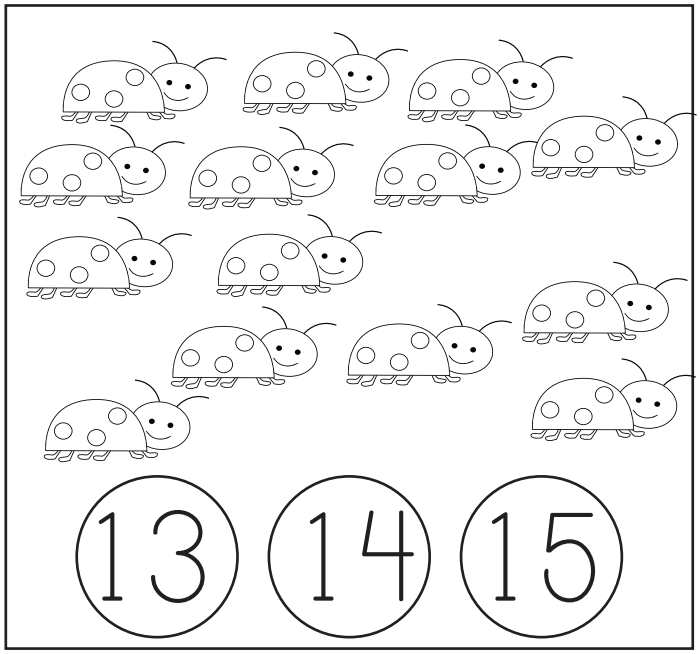

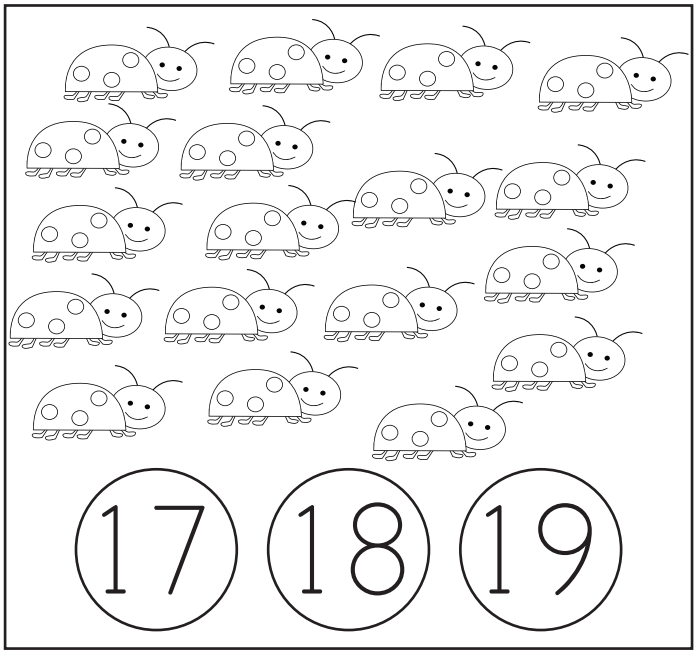

How many ladybugs do you see in each box?

Color the correct number.

Count and Color

Name_____

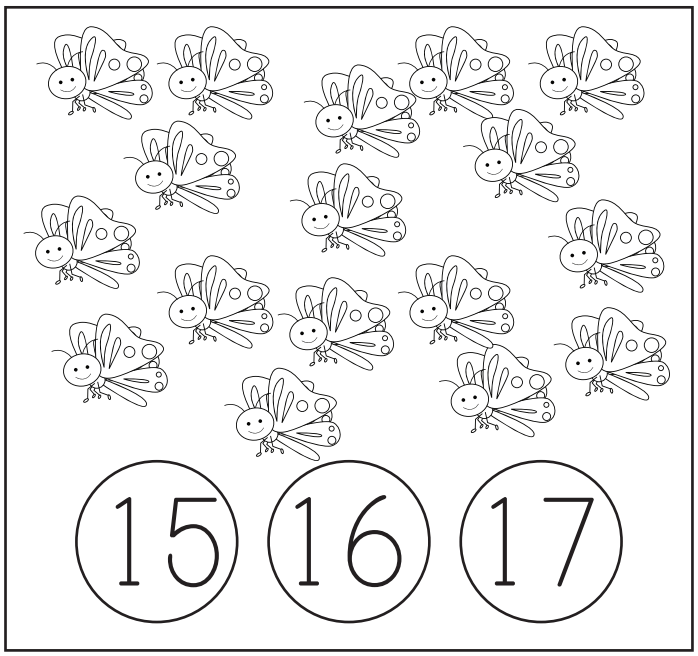

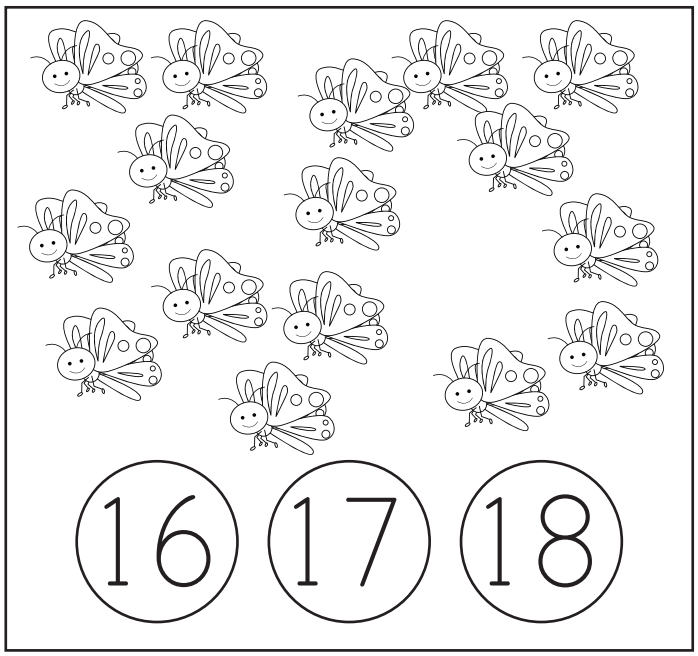

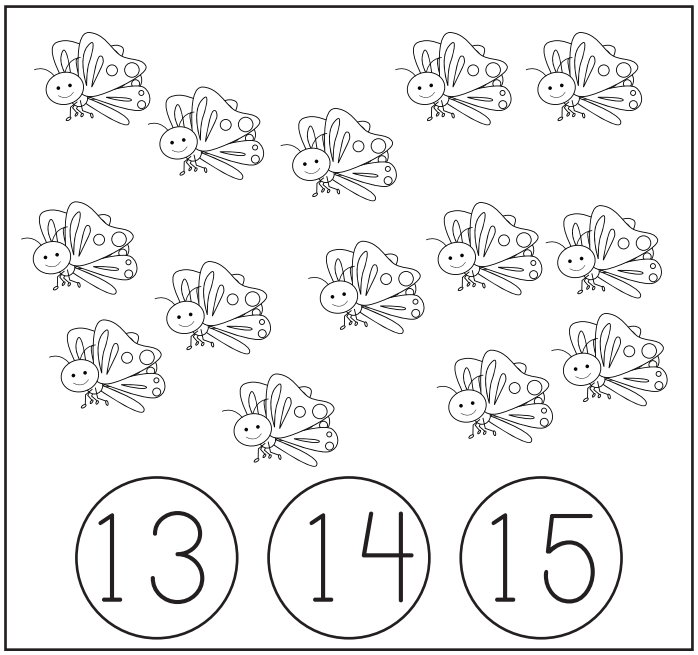

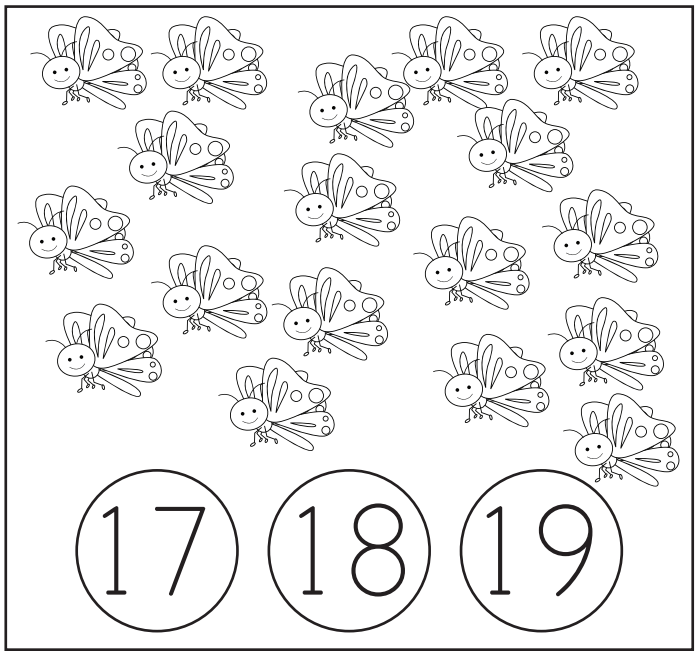

How many butterflies do you see in each box?
Color the correct number.

Missing Numbers

Name_____

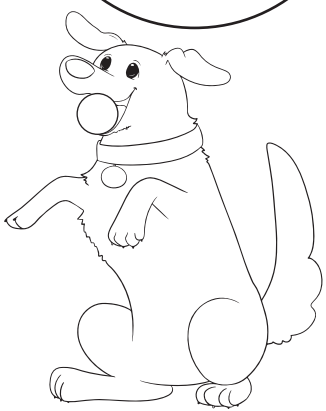

Fill in the missing numbers.

1		
	5	
10		

Missing Numbers

Name_____

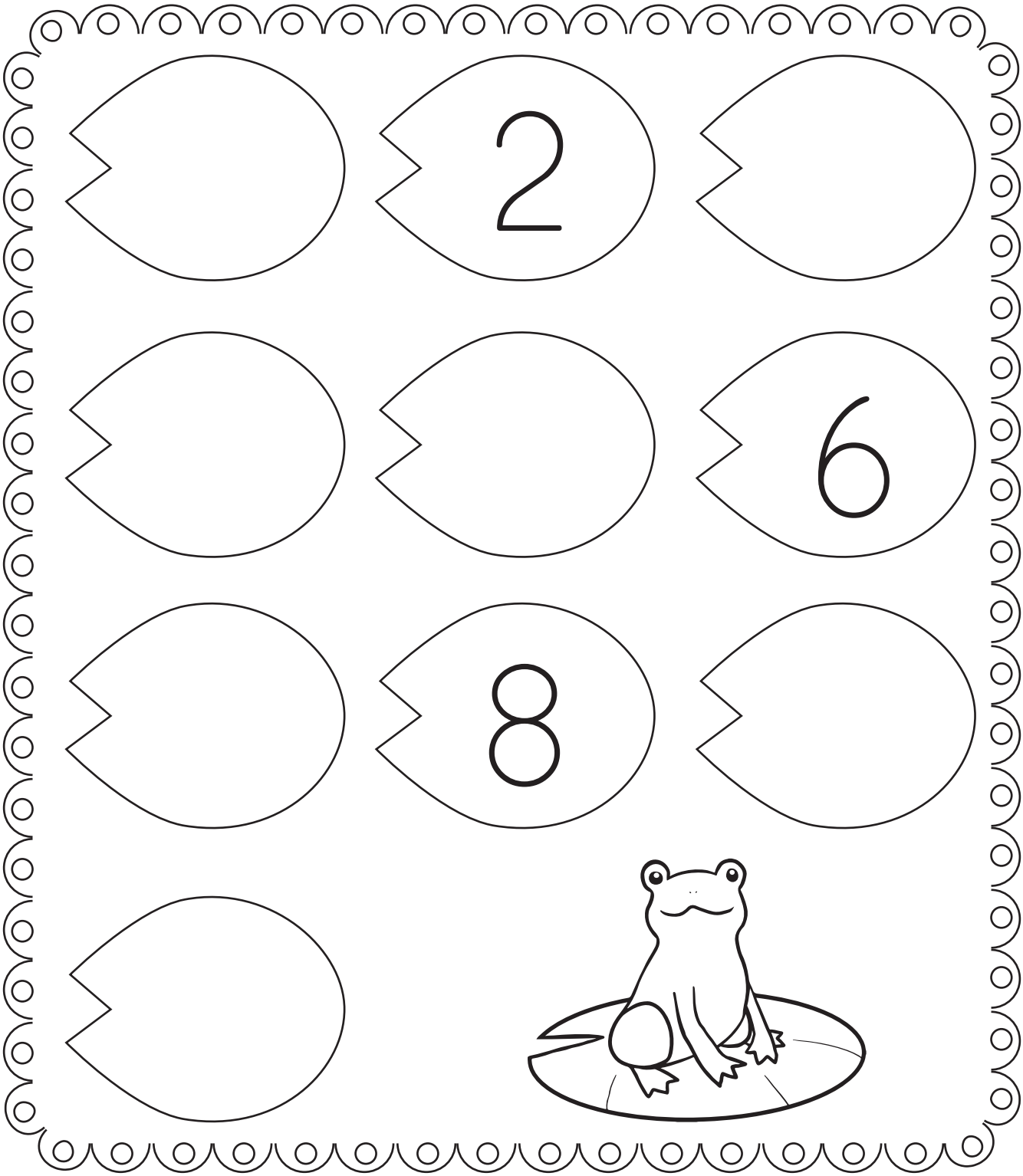

Fill in the missing numbers.

Missing Numbers

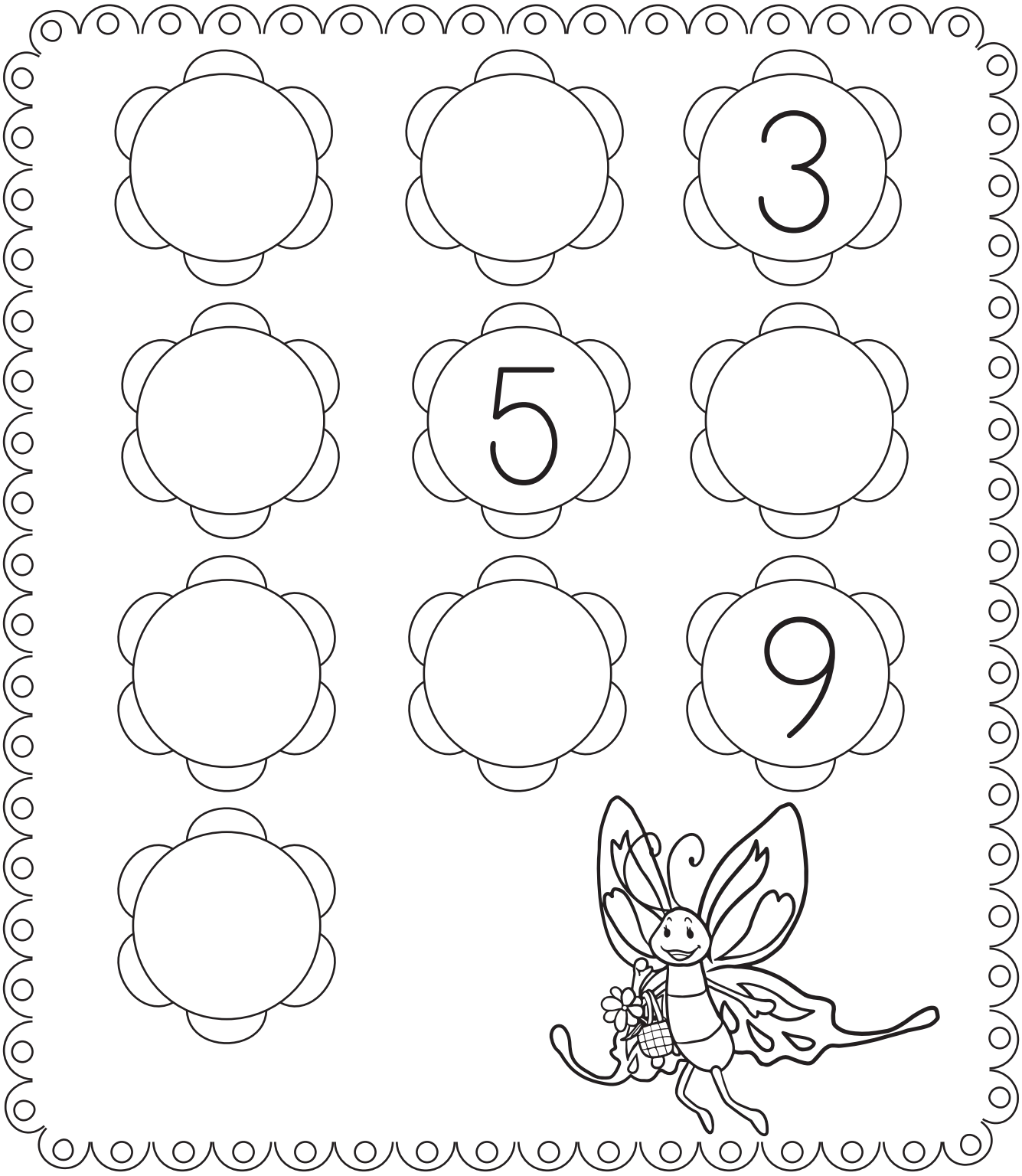

Name_____

Fill in the missing numbers.

Missing Numbers

Name_____

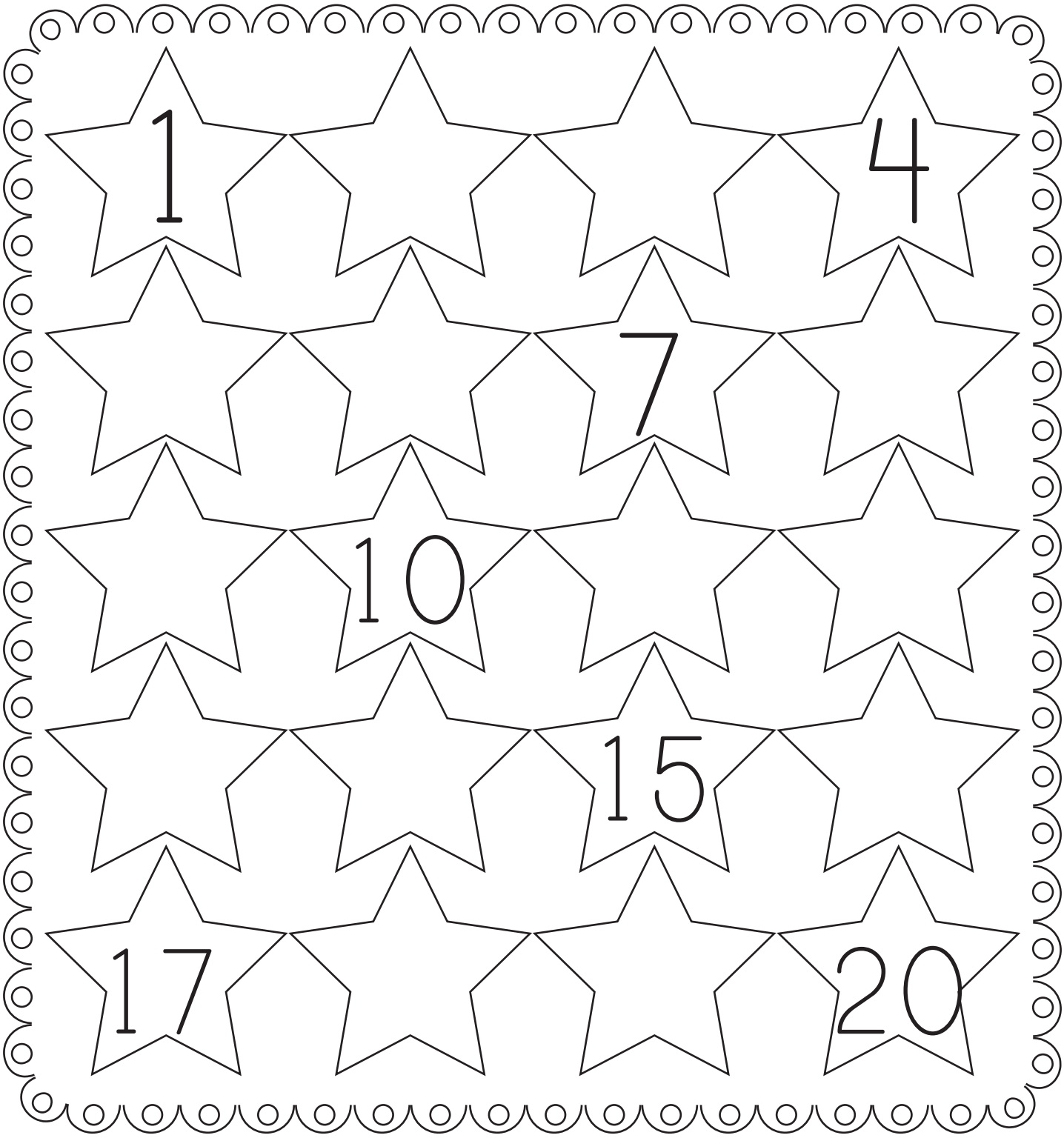

Fill in the missing numbers.

Missing Numbers

Name_____

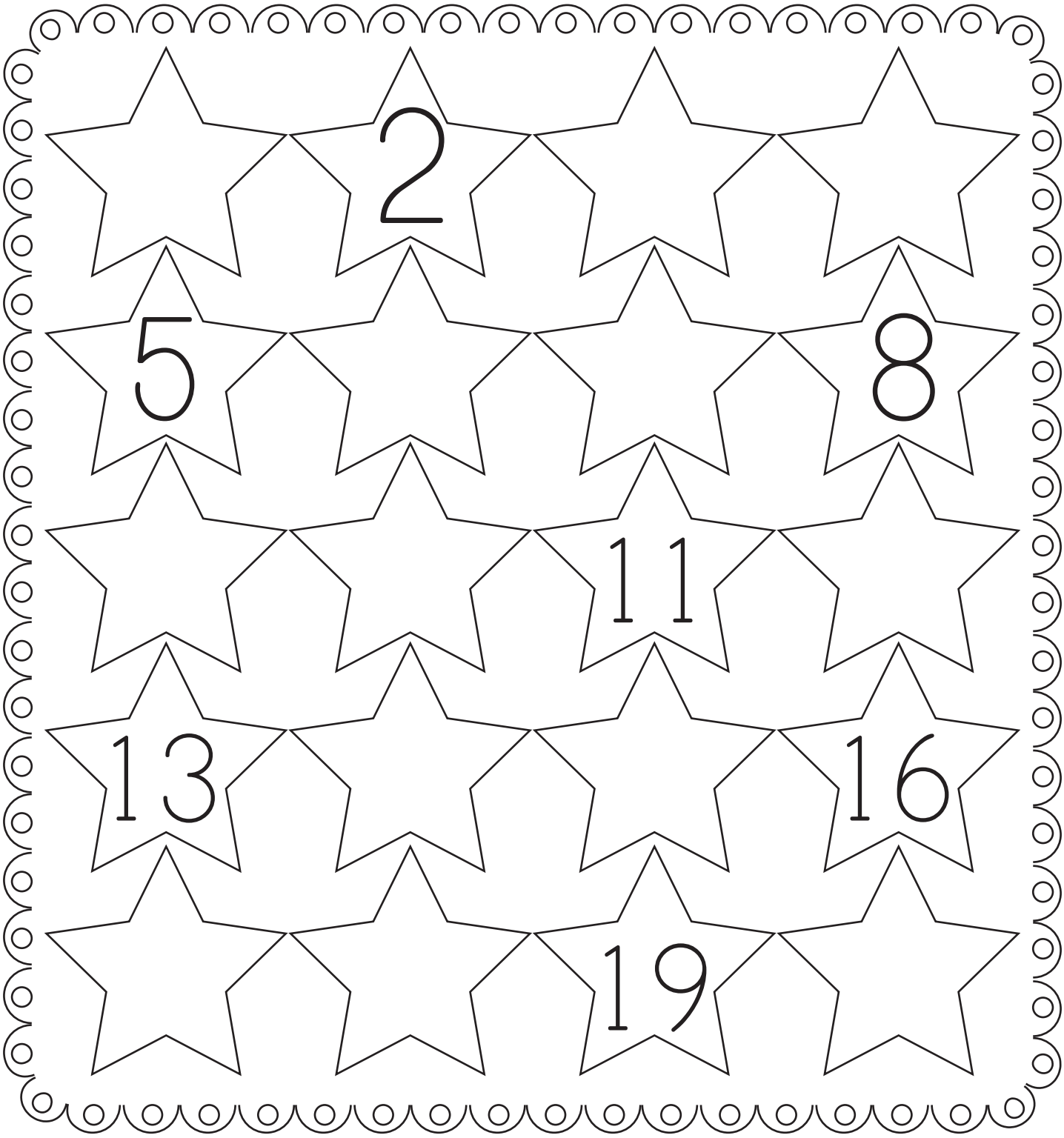

Fill in the missing numbers.

Missing Numbers

Name_____

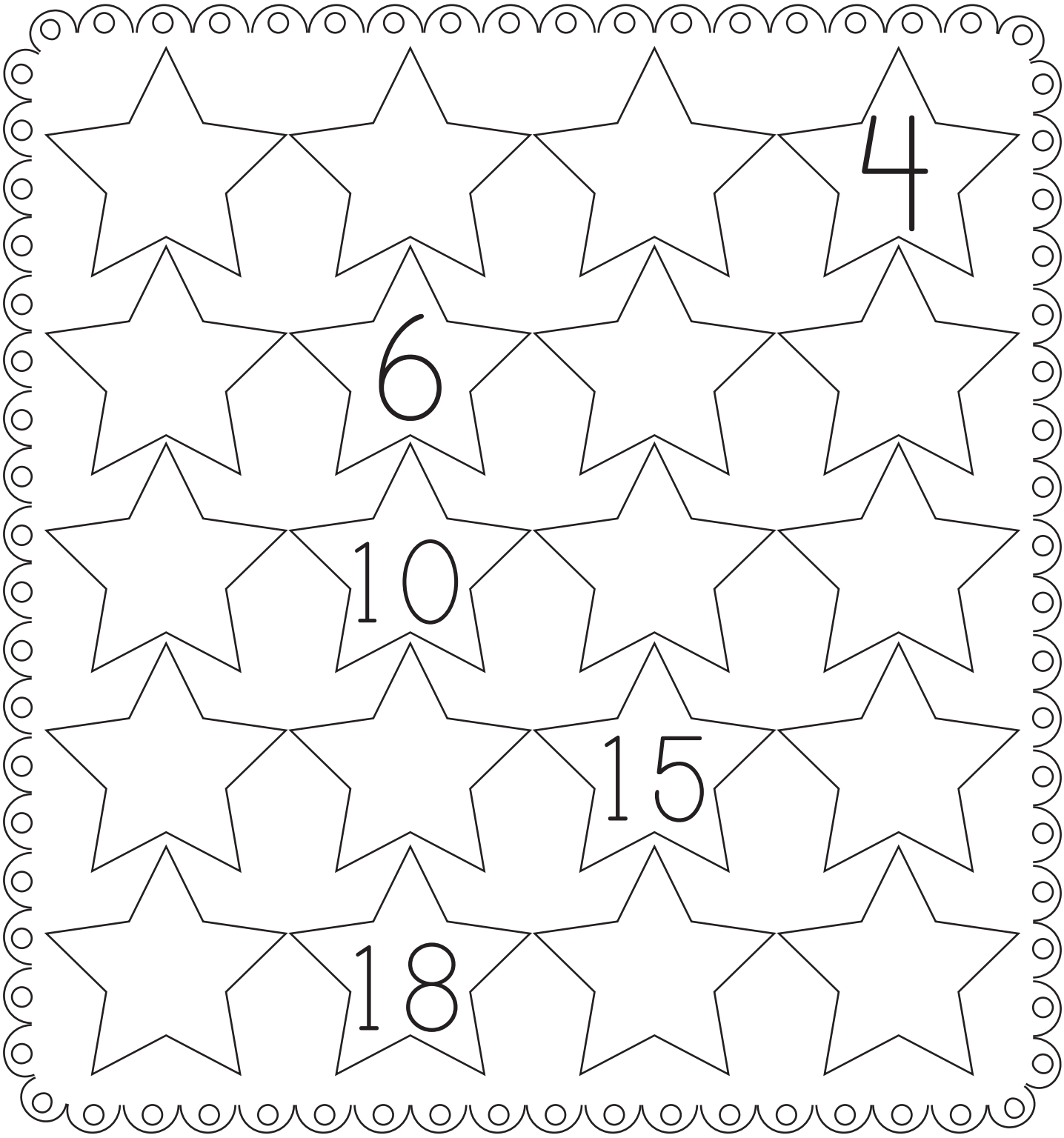

Fill in the missing numbers.

Missing Numbers

Name_____

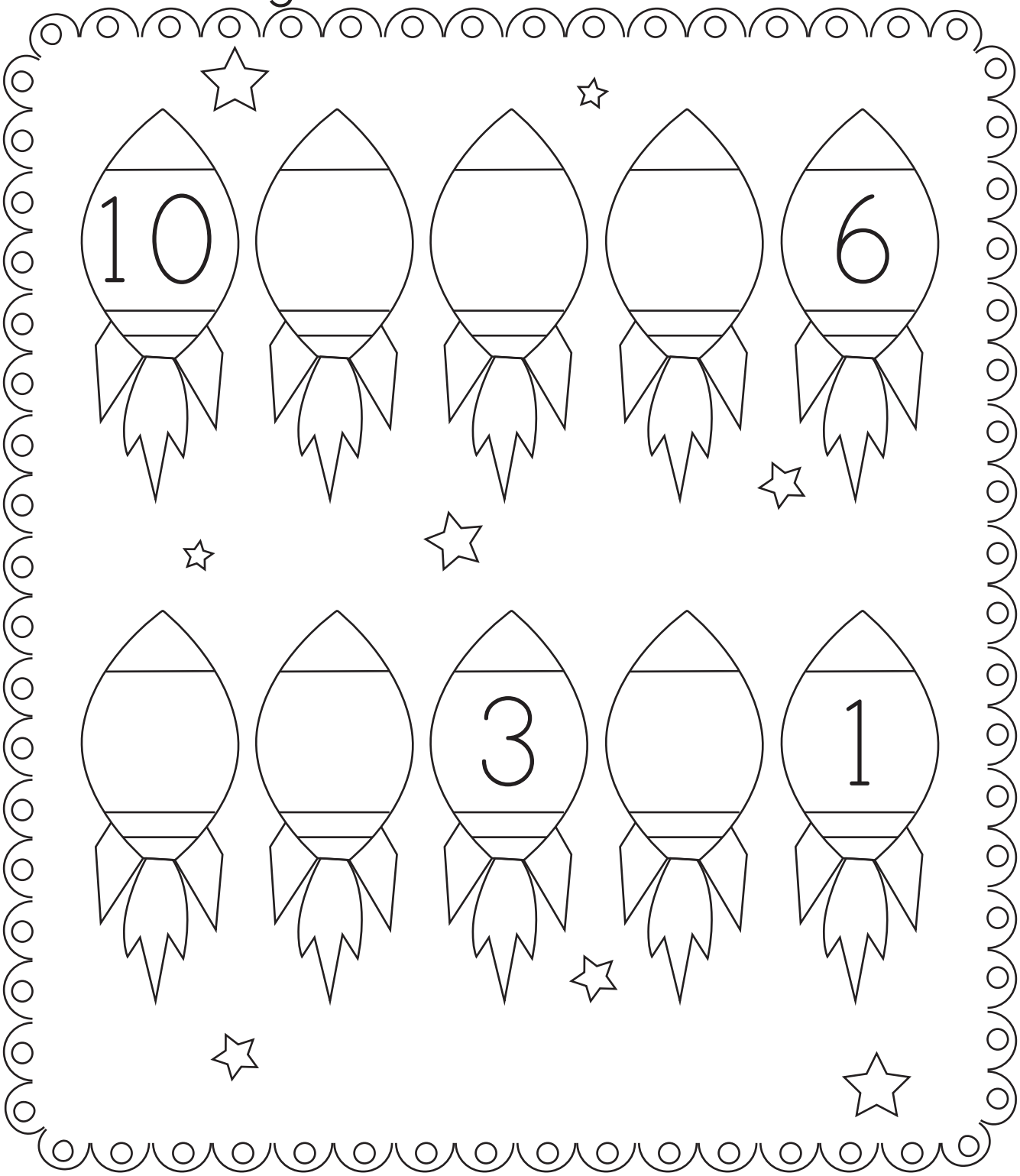

Count backwards from 10 to 1 and fill in the missing numbers.

Missing Numbers

Name_____

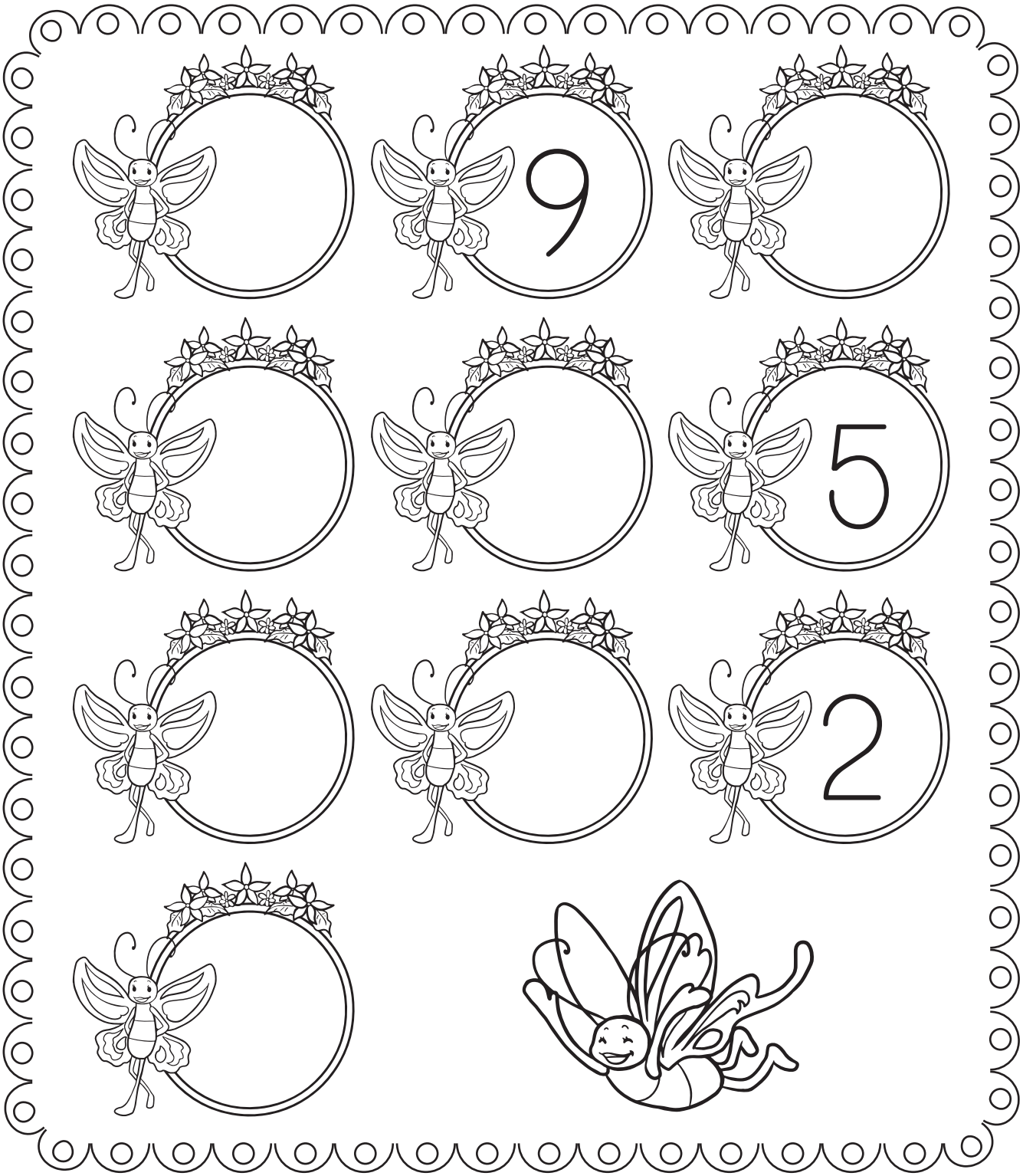

Count backwards from 10 to 1 and fill in the missing numbers.

Missing Numbers

Name_____

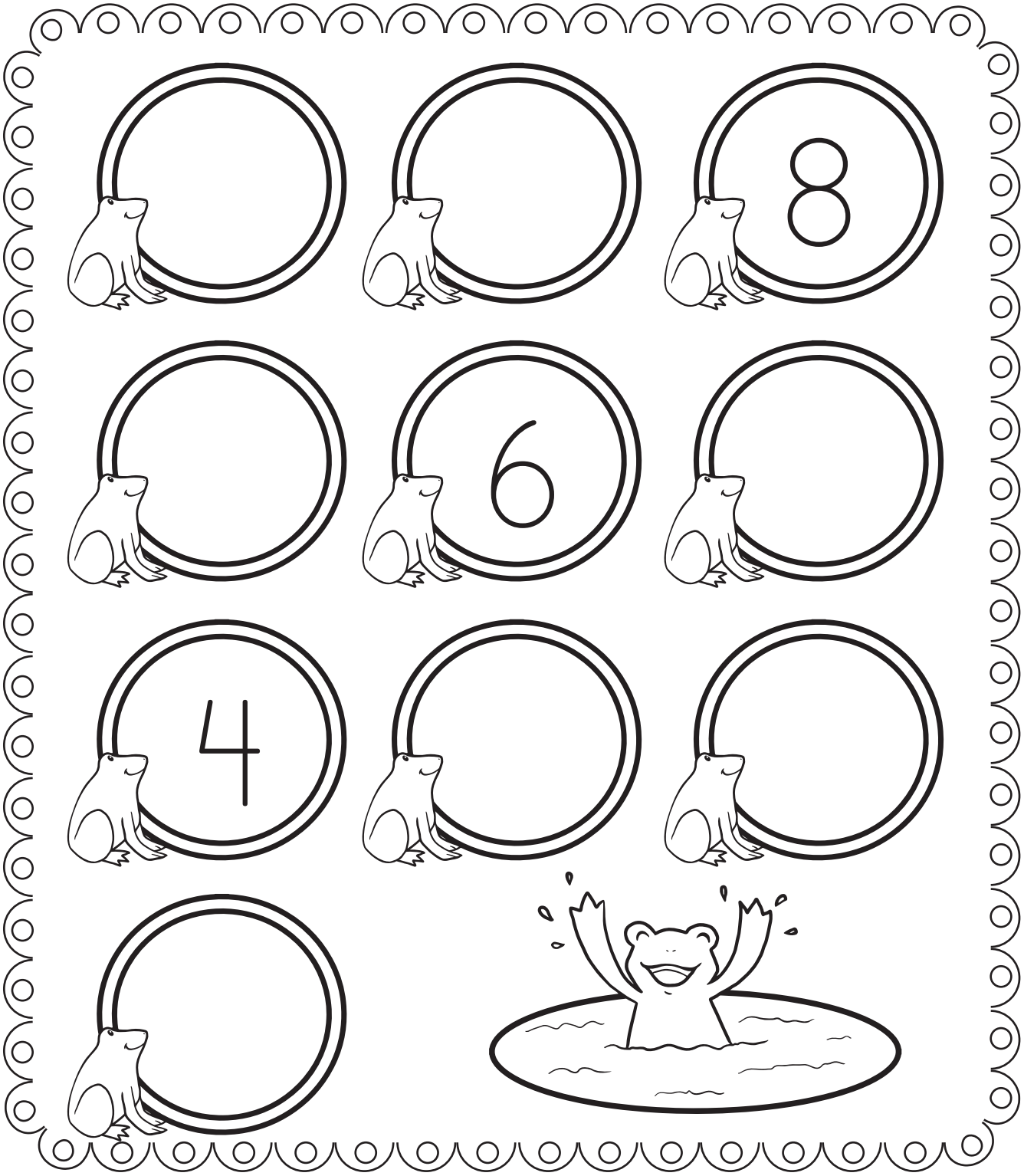

Count backwards from 10 to 1 and fill in the missing numbers.

Missing Numbers

Name_____

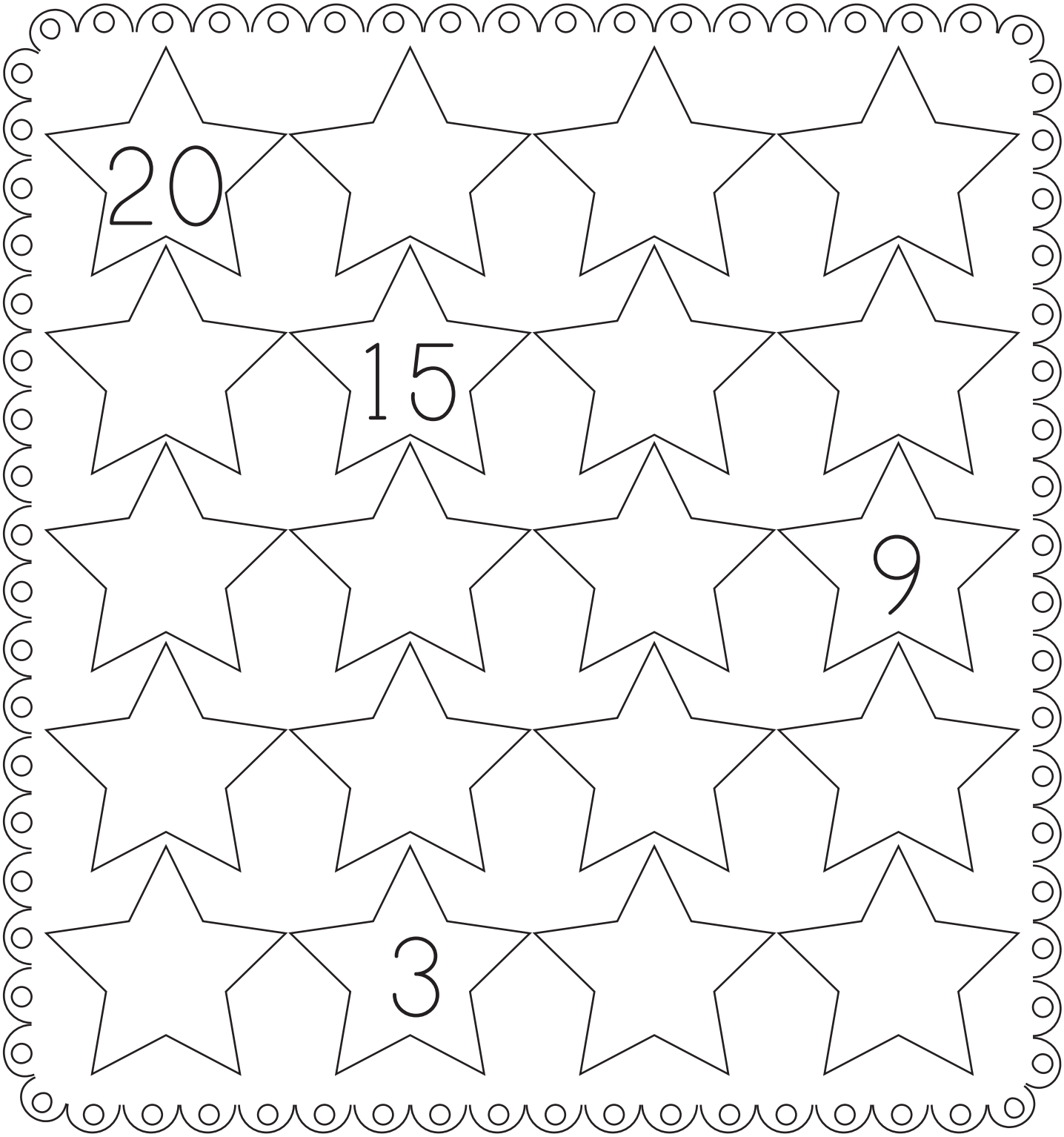

Count backwards from 20 to 1 and fill in the missing numbers.

Missing Numbers

Name_____

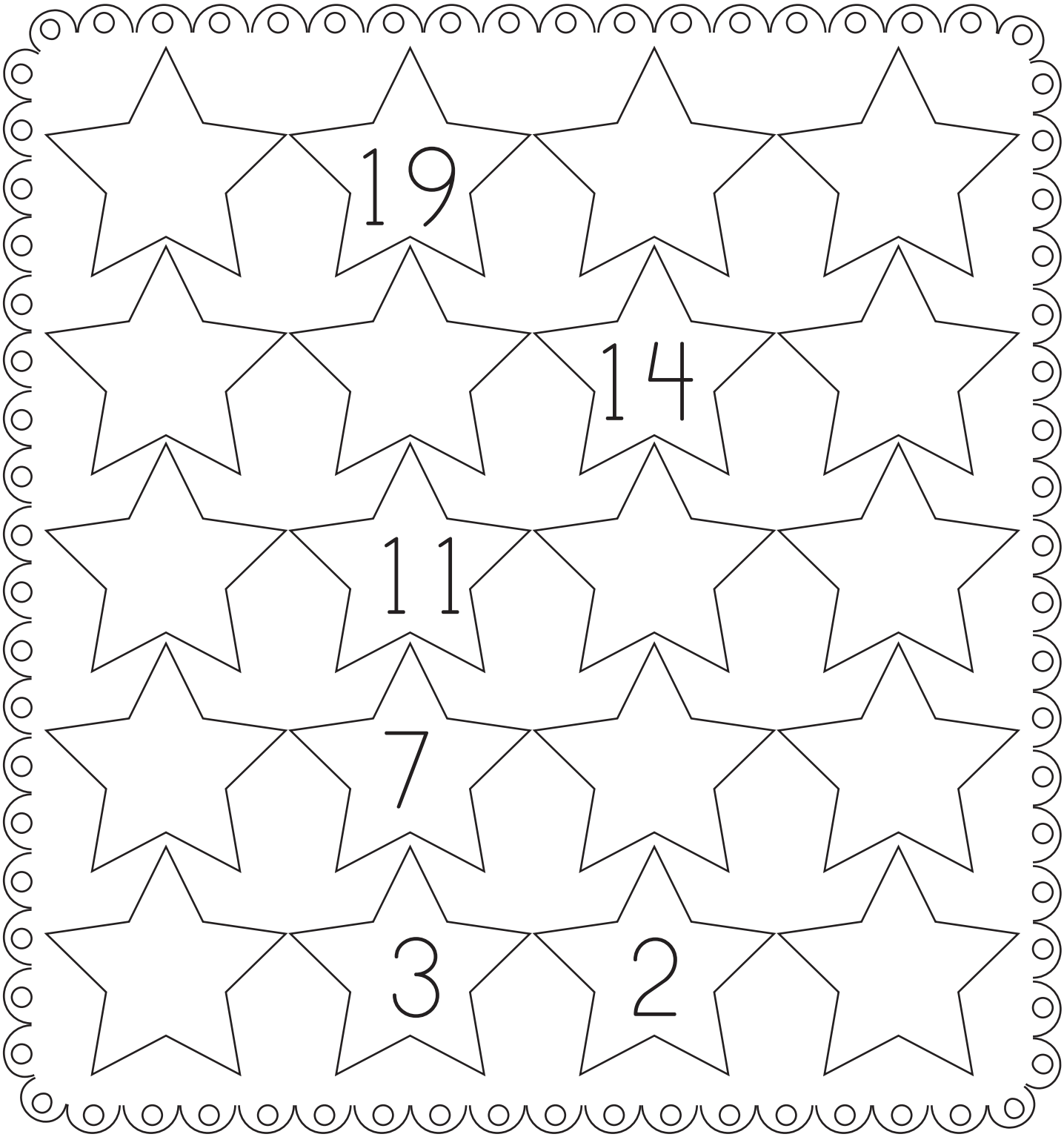

Count backwards from 20 to 1 and fill in the missing numbers.

Missing Numbers

Name_____

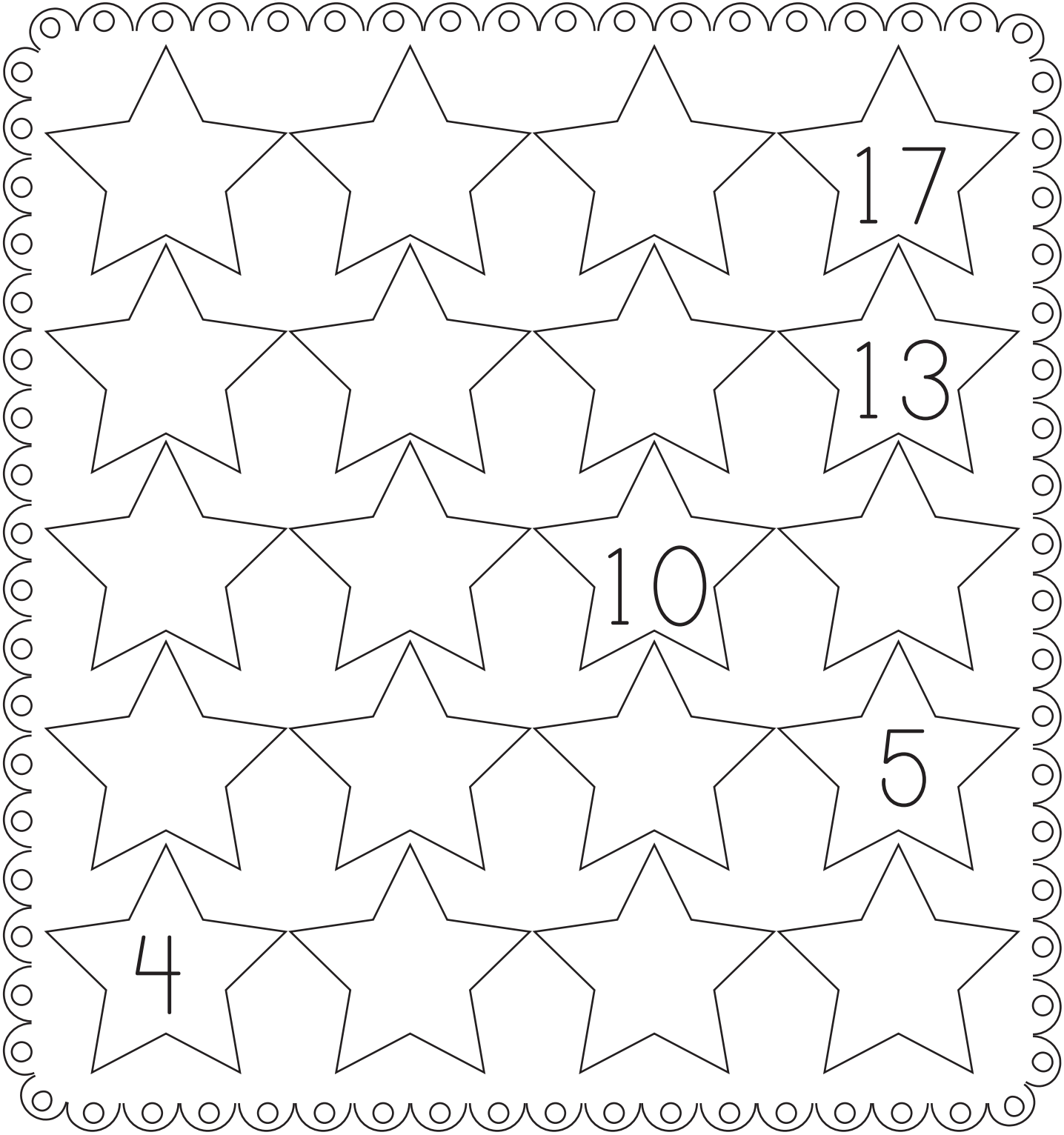

Count backwards from 20 to 1 and fill in the missing numbers.

Before and After Numbers

Name_____

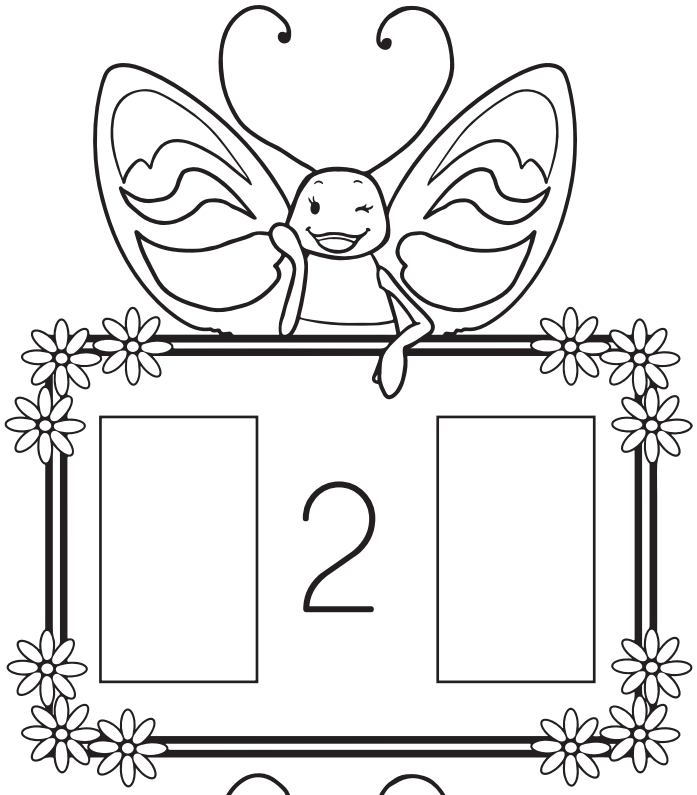

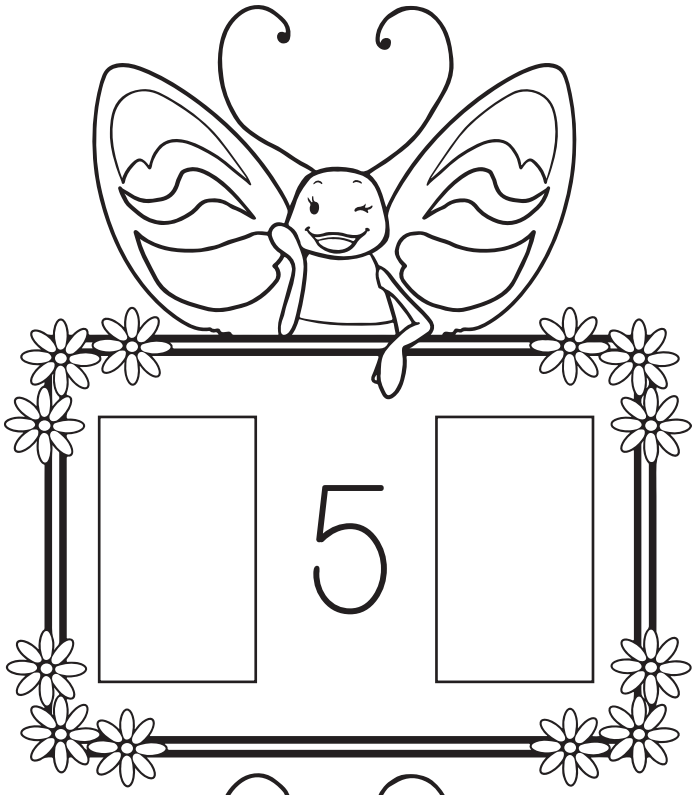

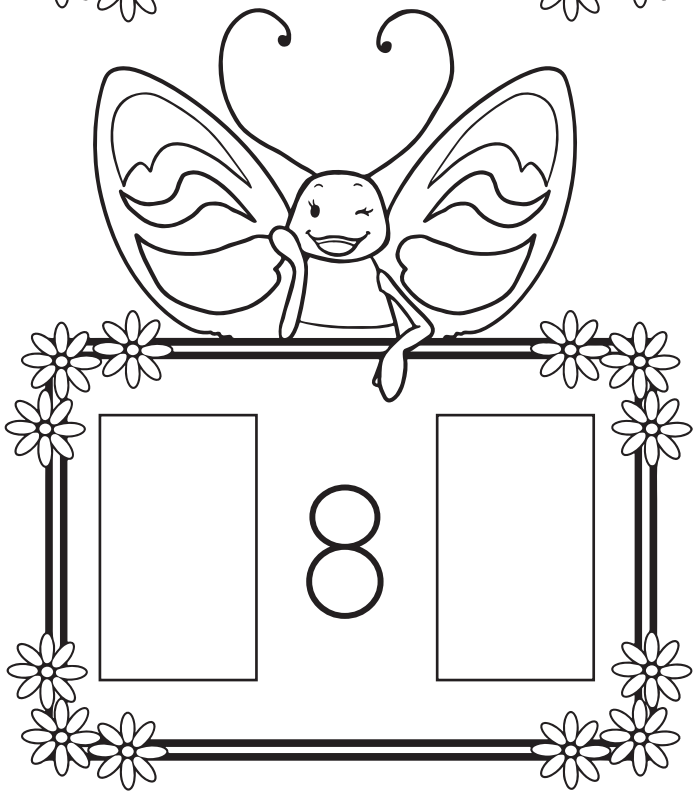

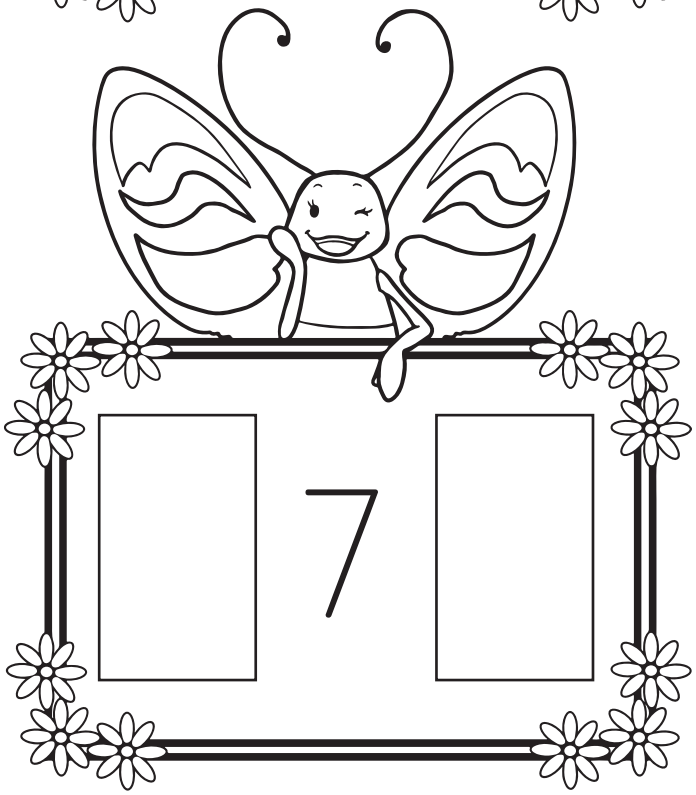

Write the numbers that come before and after the number in each box.

Before and After Numbers

Name_____

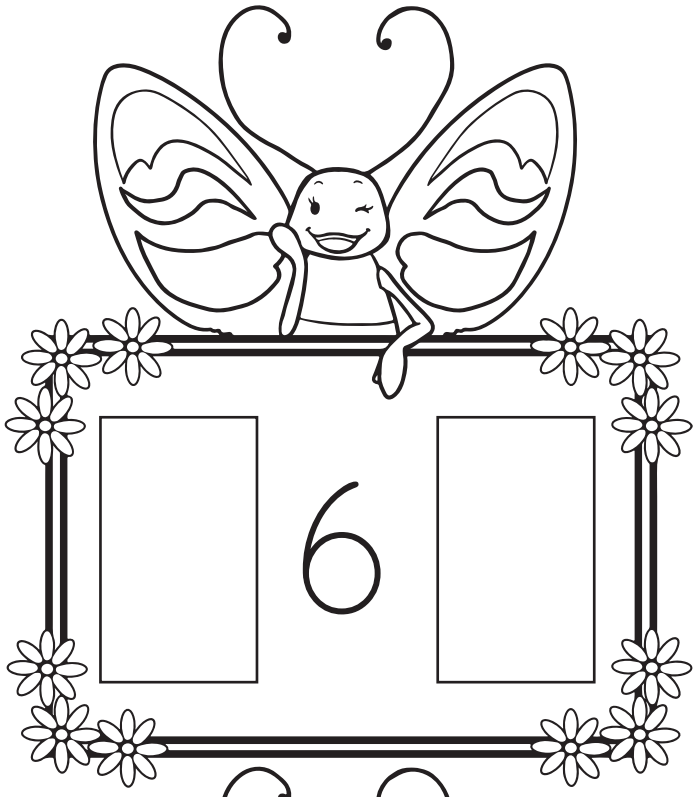

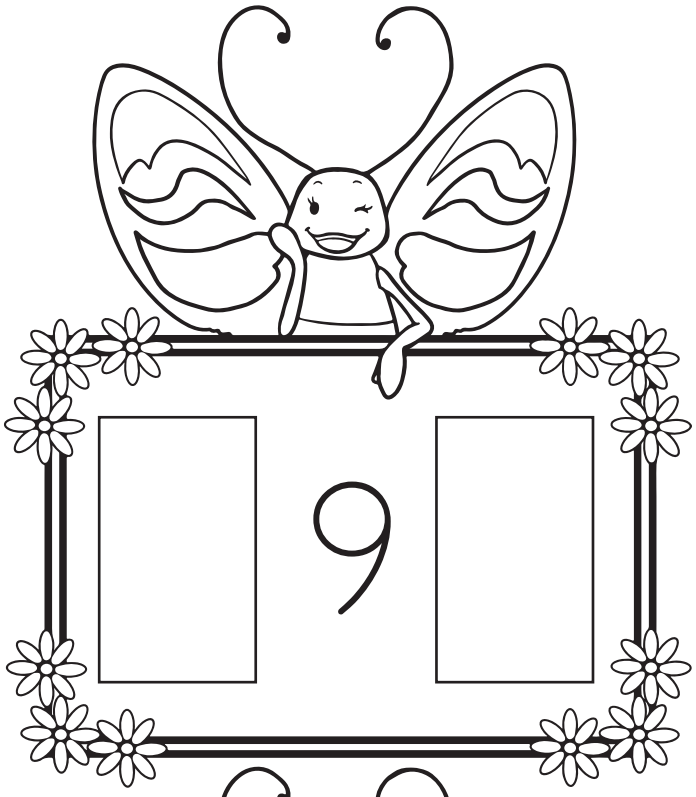

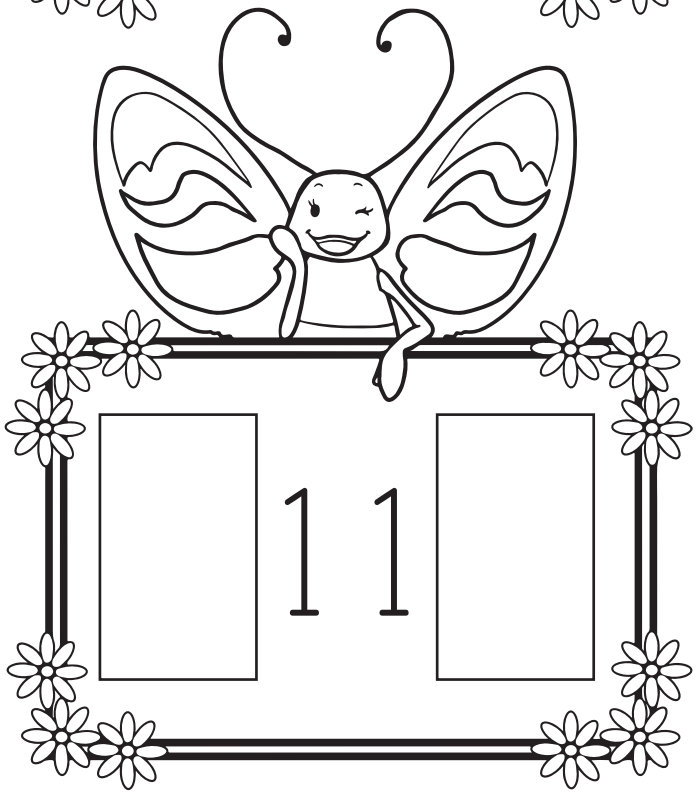

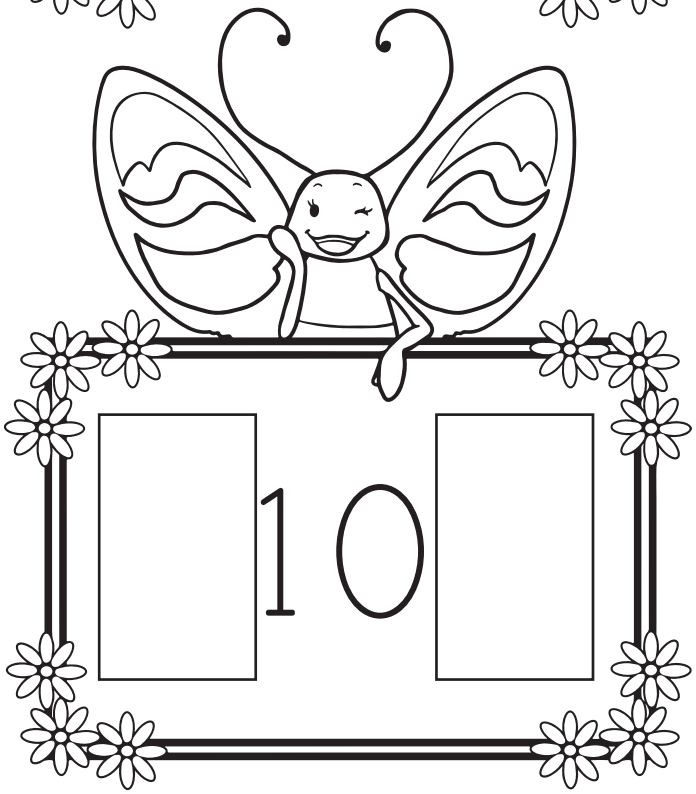

Write the numbers that come before and after the number in each box.

Before and After Numbers

Name_____

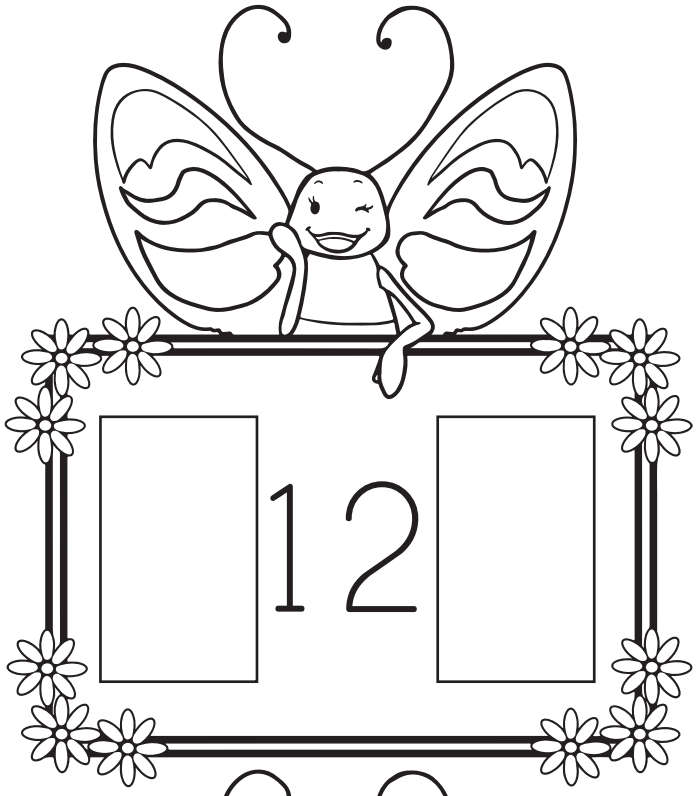

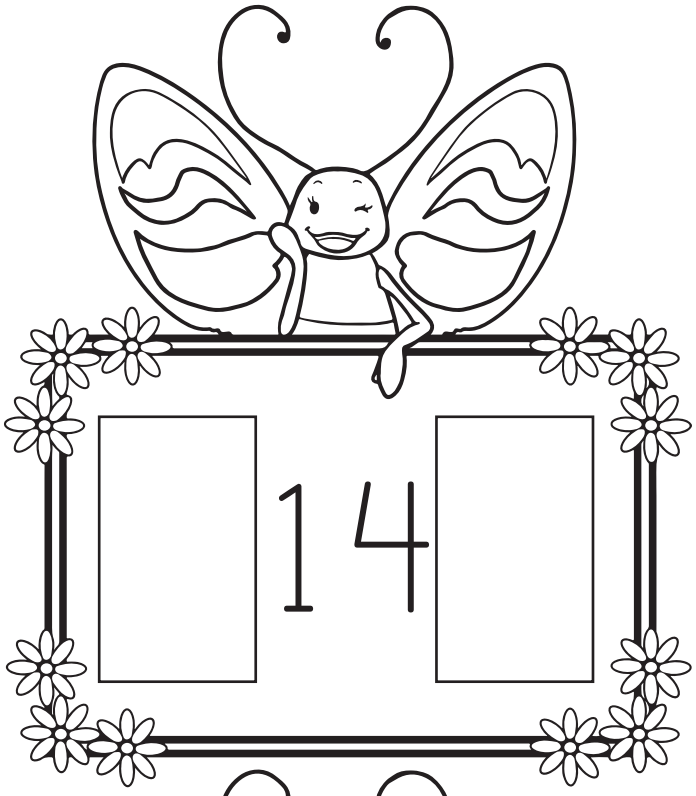

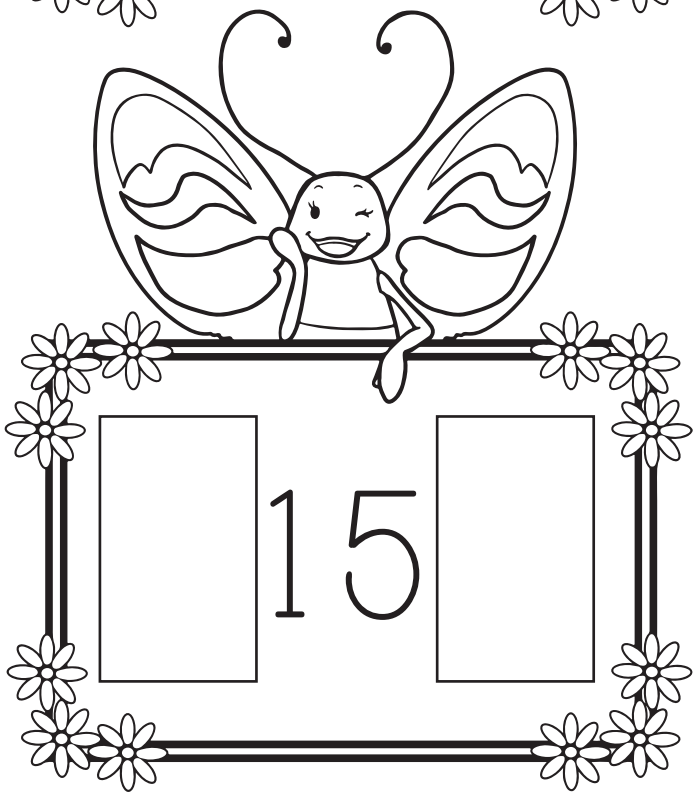

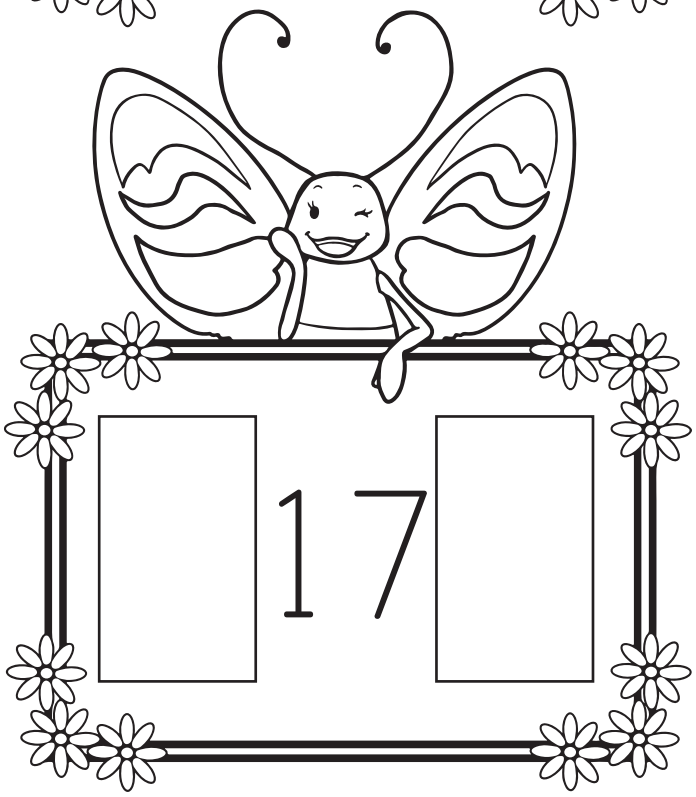

Write the numbers that come before and after the number in each box.

Before and After Numbers

Name_____

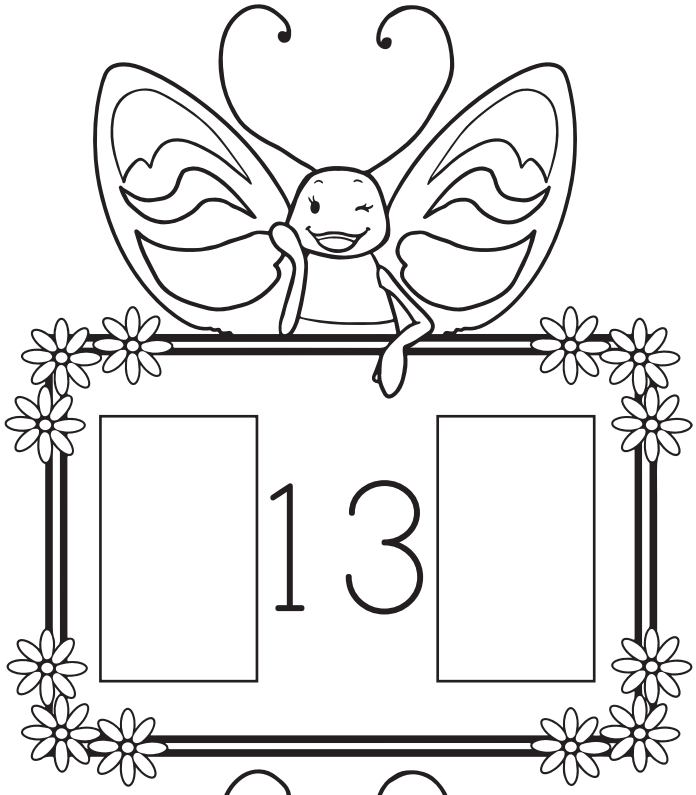

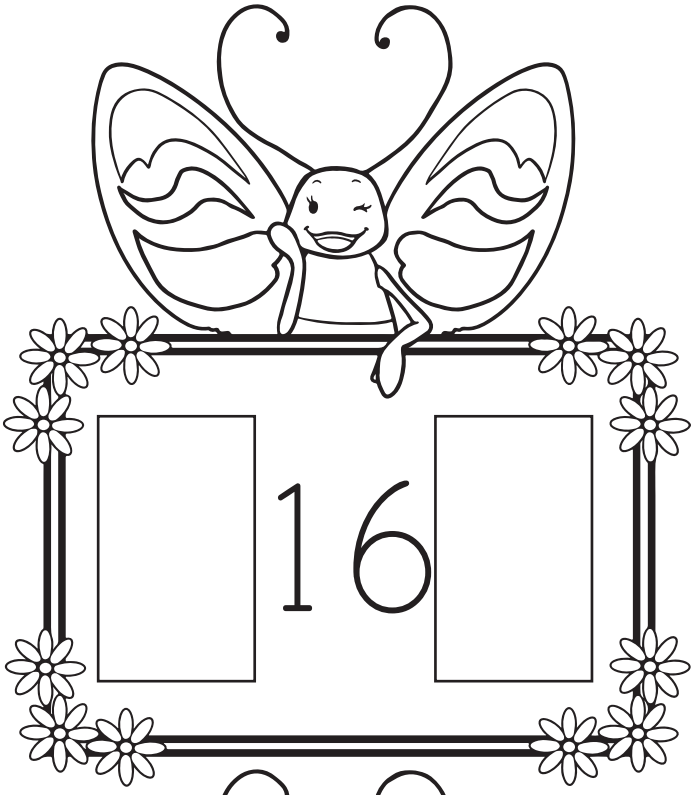

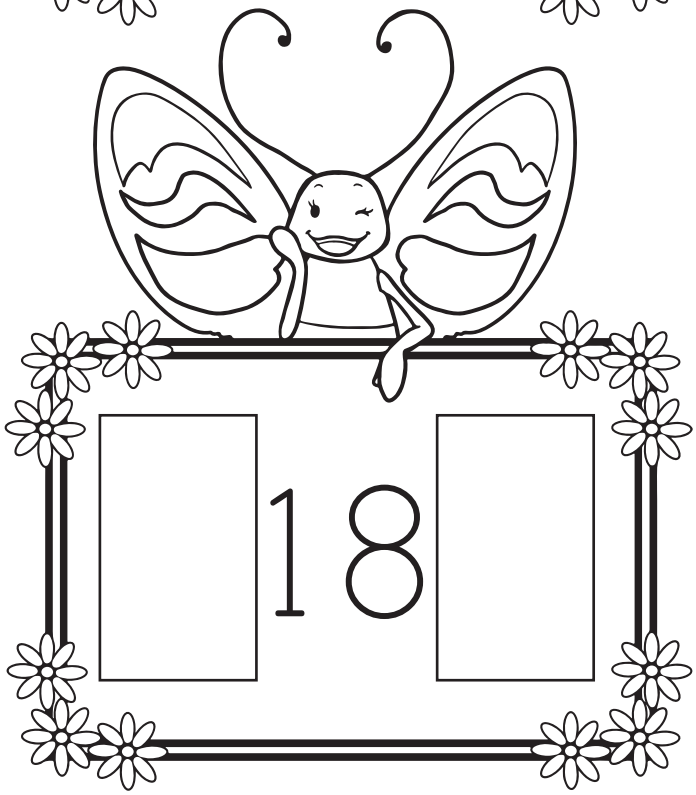

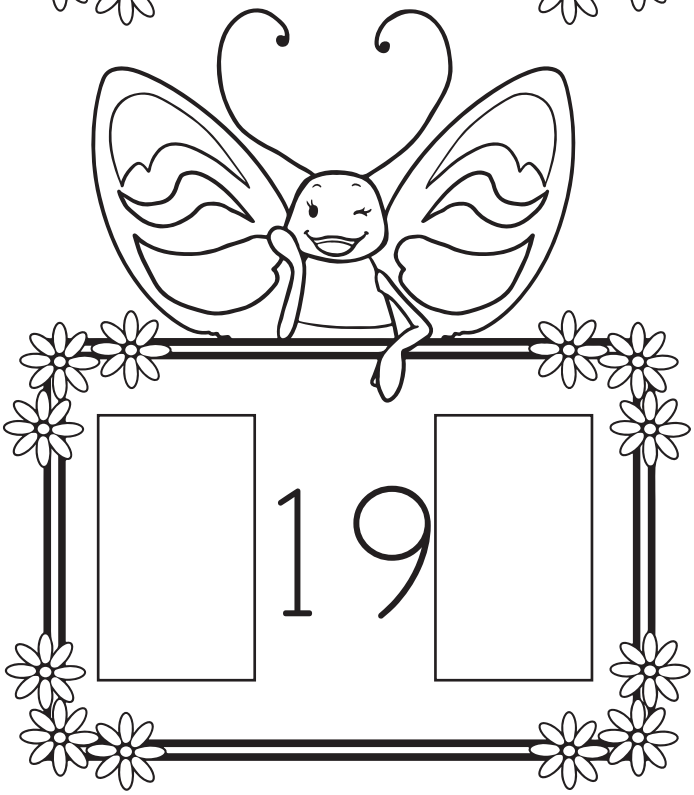

Write the numbers that come before and after the number in each box.

Counting Animals

Name_____

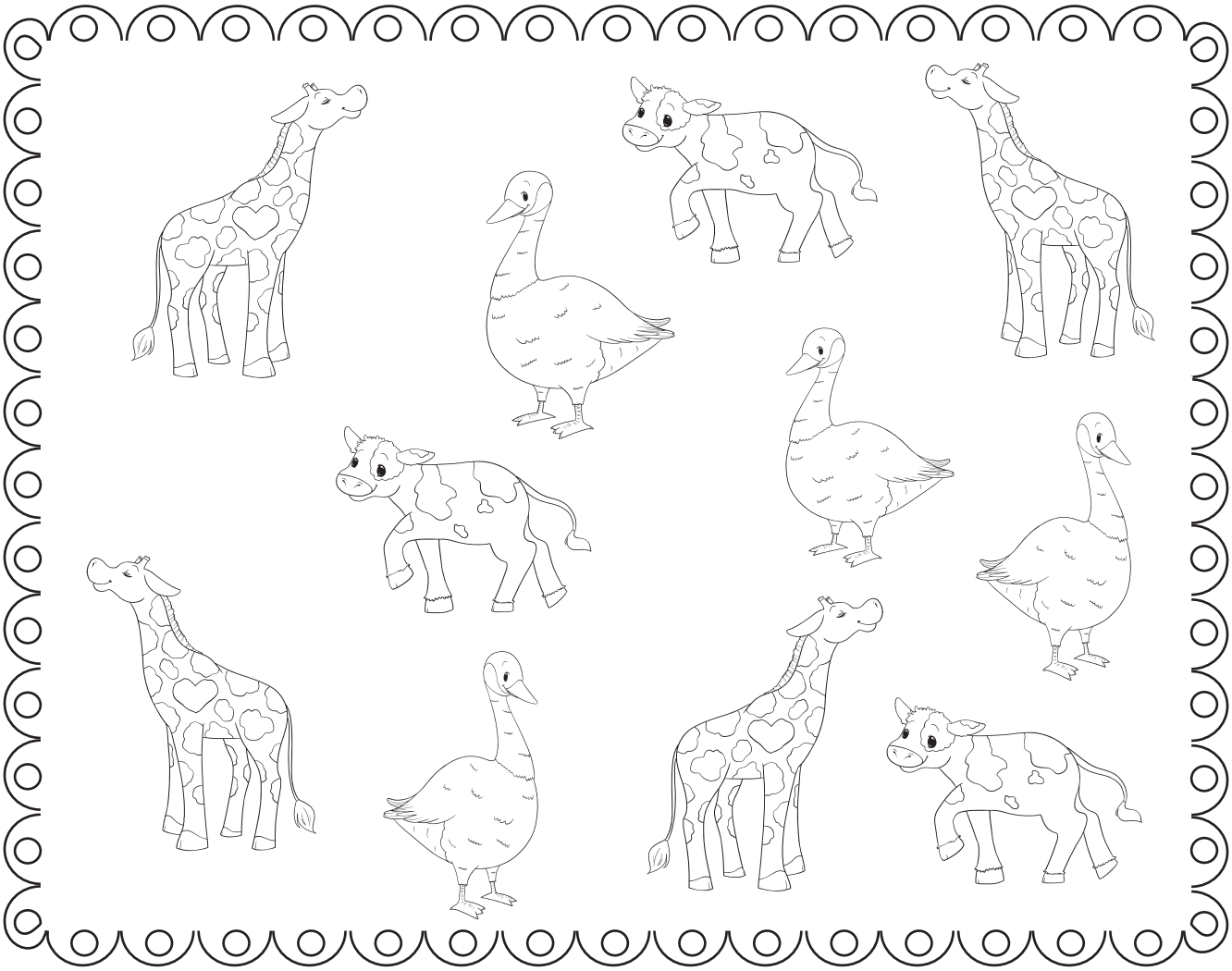

Count the number of animals. Write the total number of each animal at the bottom.

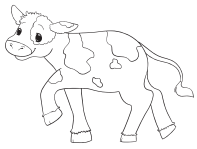 = ☐ 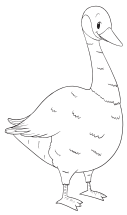 = ☐ 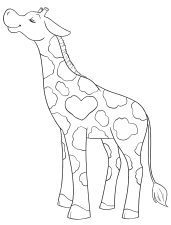 = ☐

Counting Animals

Name_____

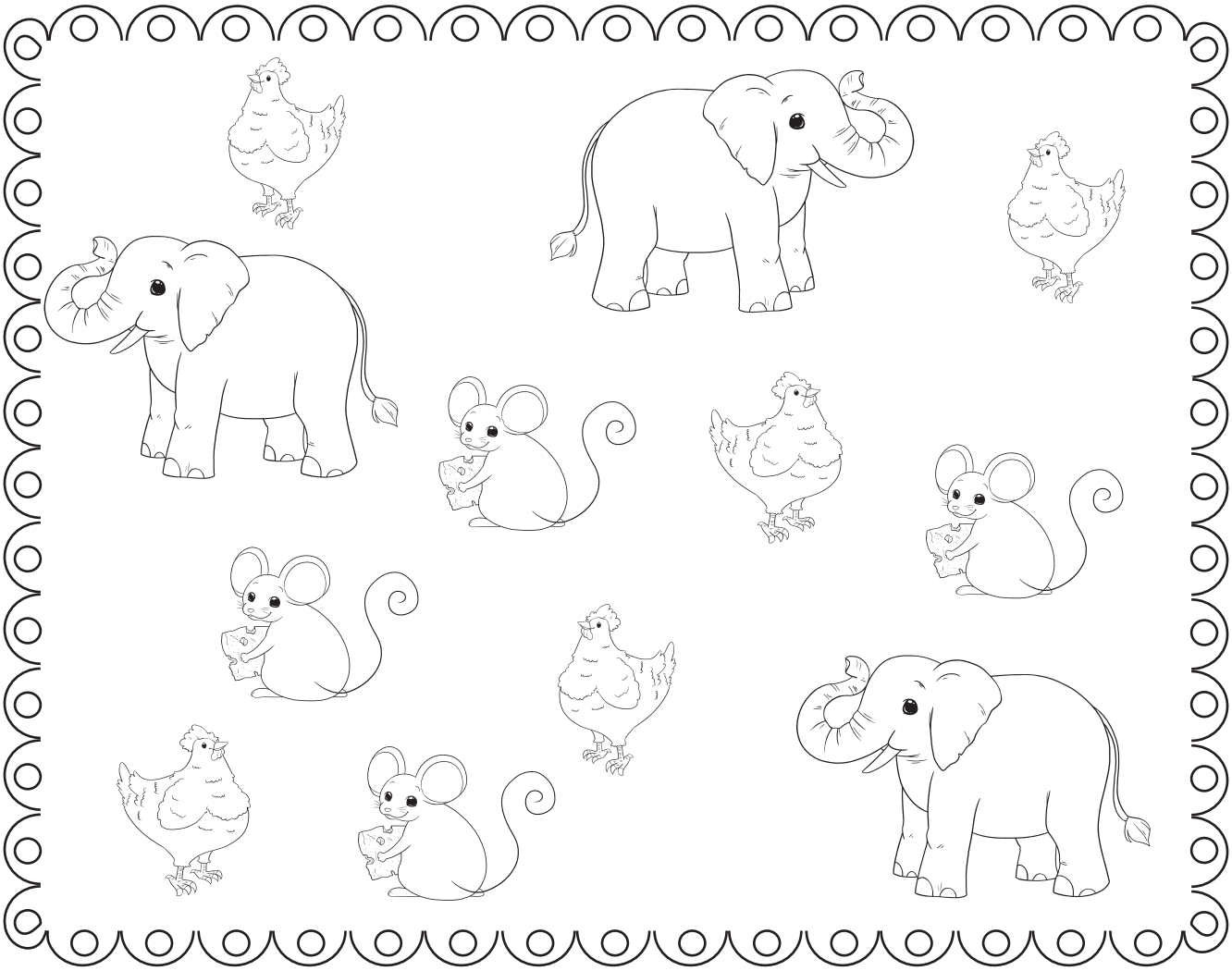

Count the number of animals. Write the total number of each animal at the bottom.

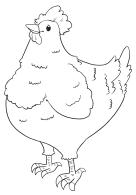 = ☐ 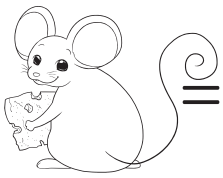 = ☐ 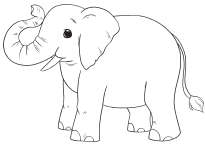 = ☐

Counting Animals

Name_____

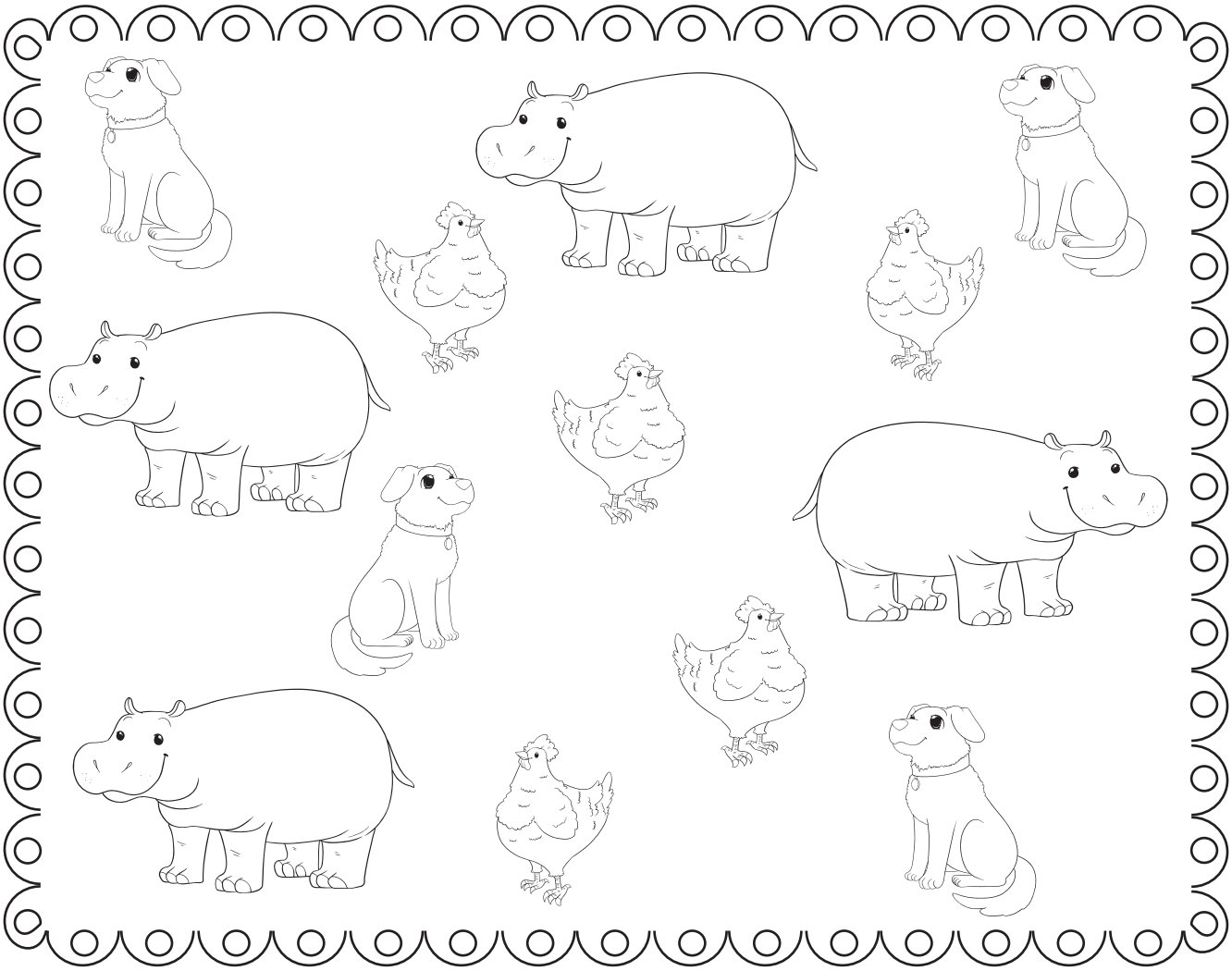

Count the number of animals. Write the total number of each animal at the bottom.

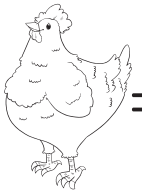 = ☐

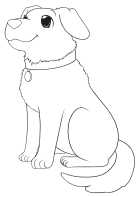 = ☐

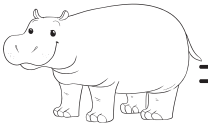 = ☐

Counting Animals

Name_____

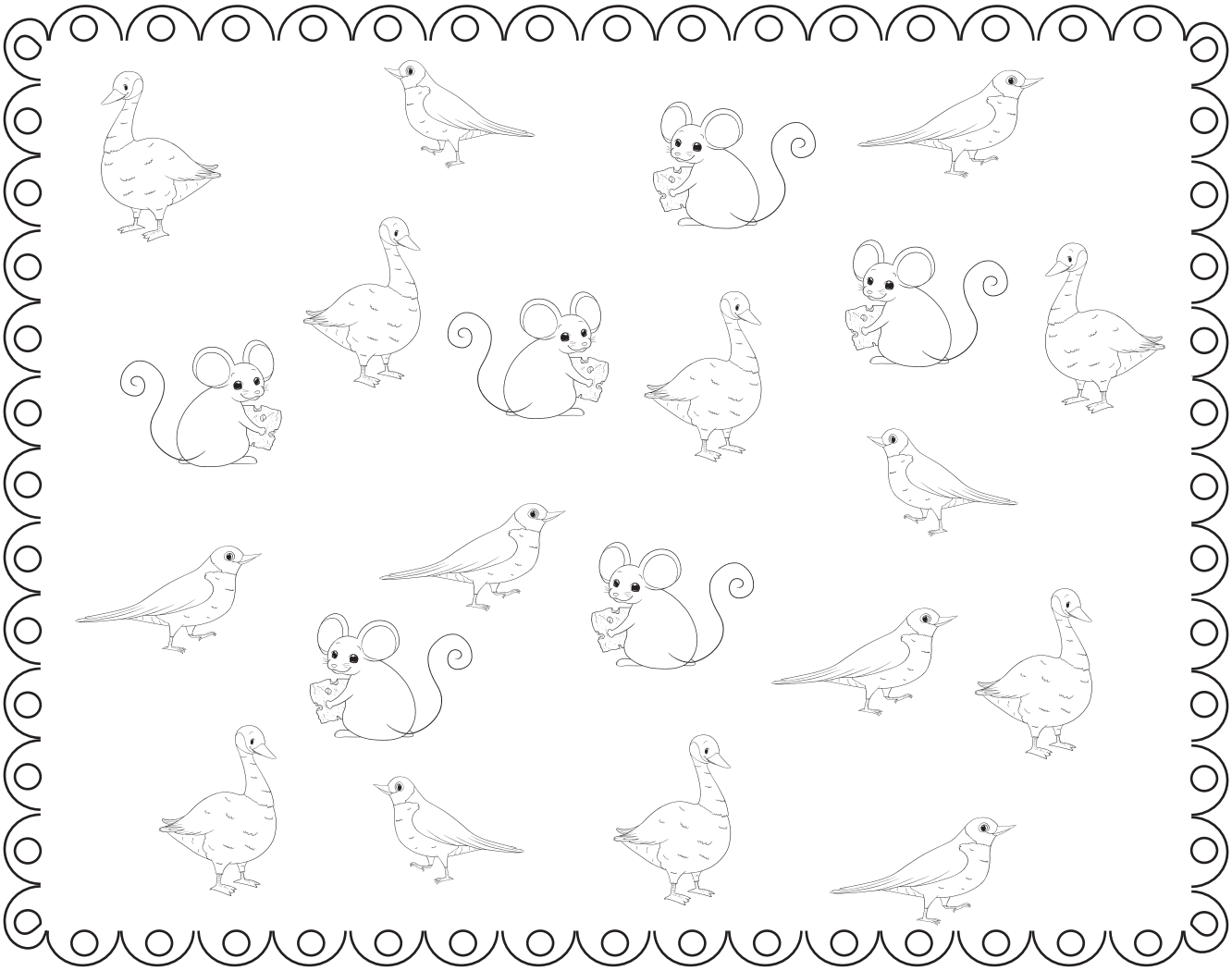

Count the number of animals. Write the total number of each animal at the bottom.

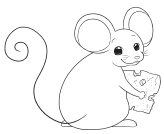 = ☐

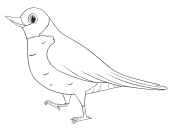 = ☐

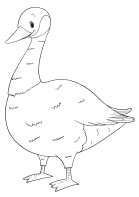 = ☐

Counting Animals

Name_____

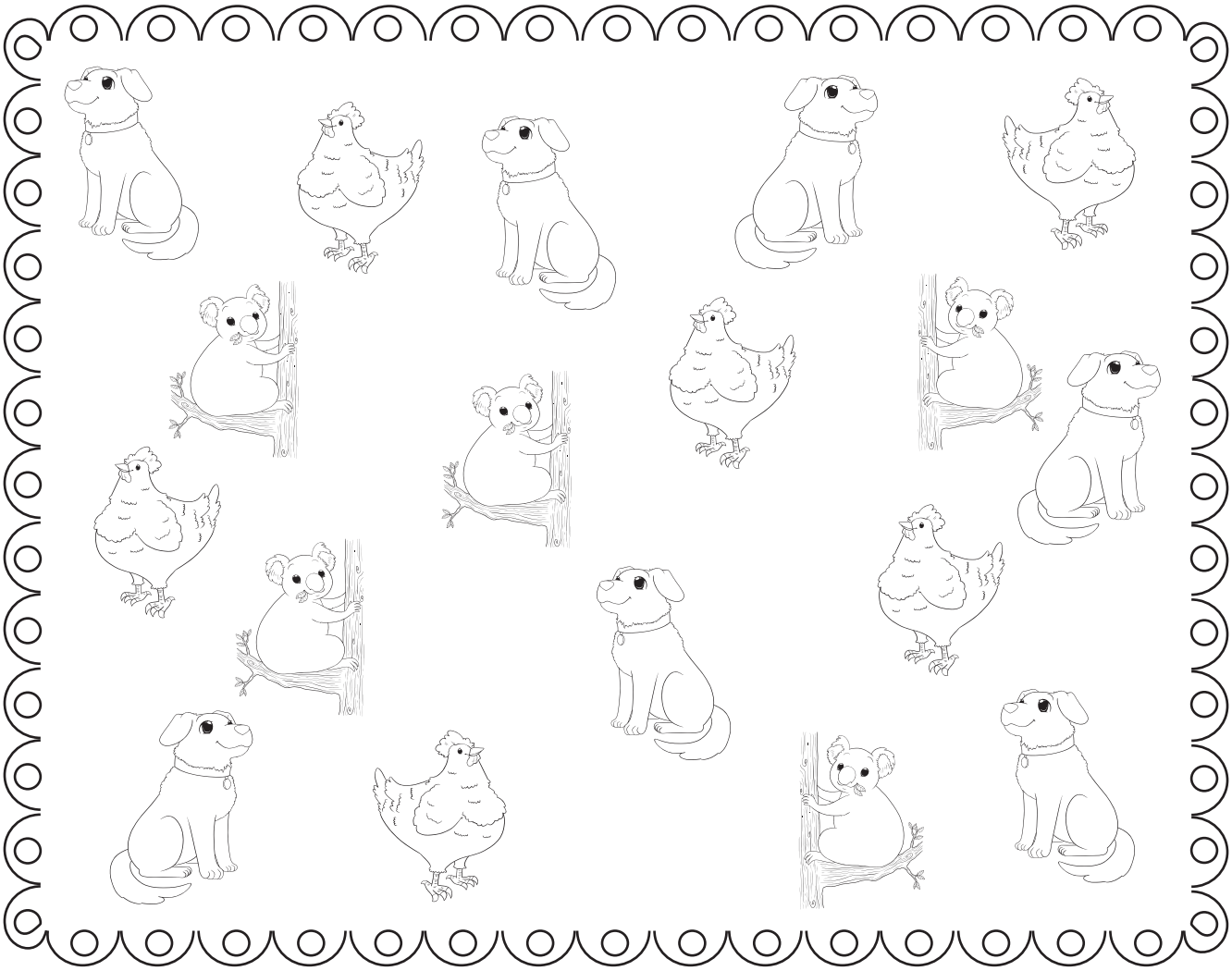

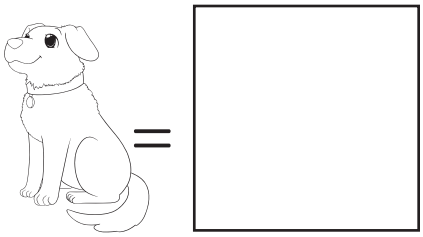

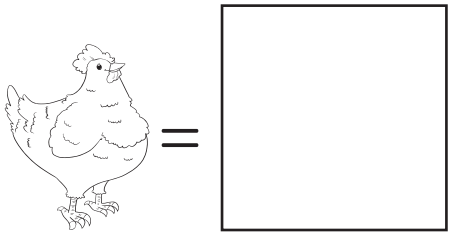

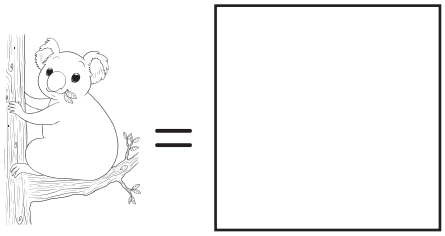

Count the number of animals. Write the total number of each animal at the bottom.

Counting Bugs

Name_____

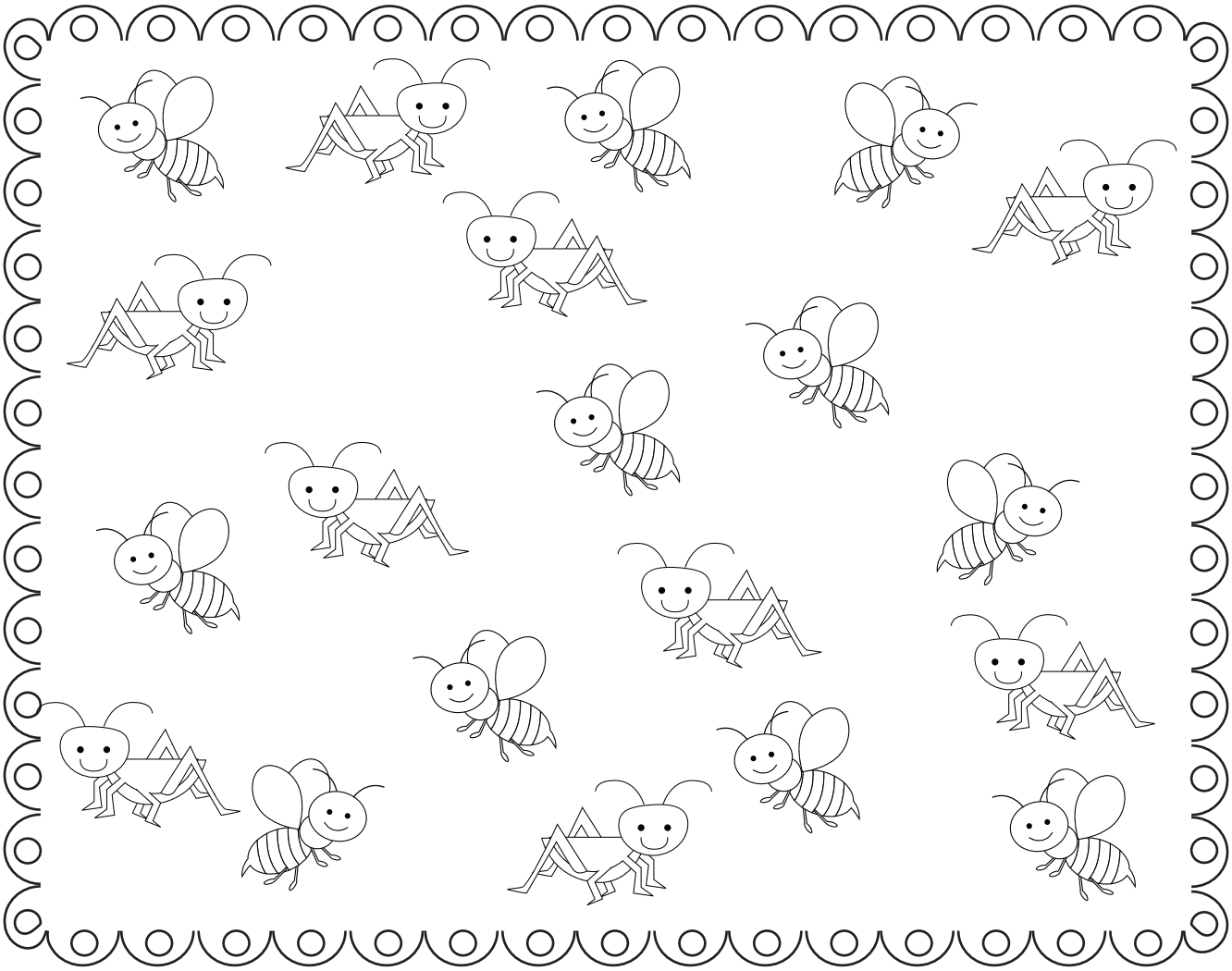

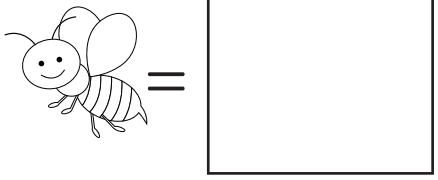

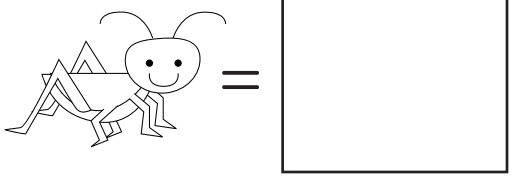

Count the number of bugs. Write the total number of each bug at the bottom.

Counting Bugs

Name_____

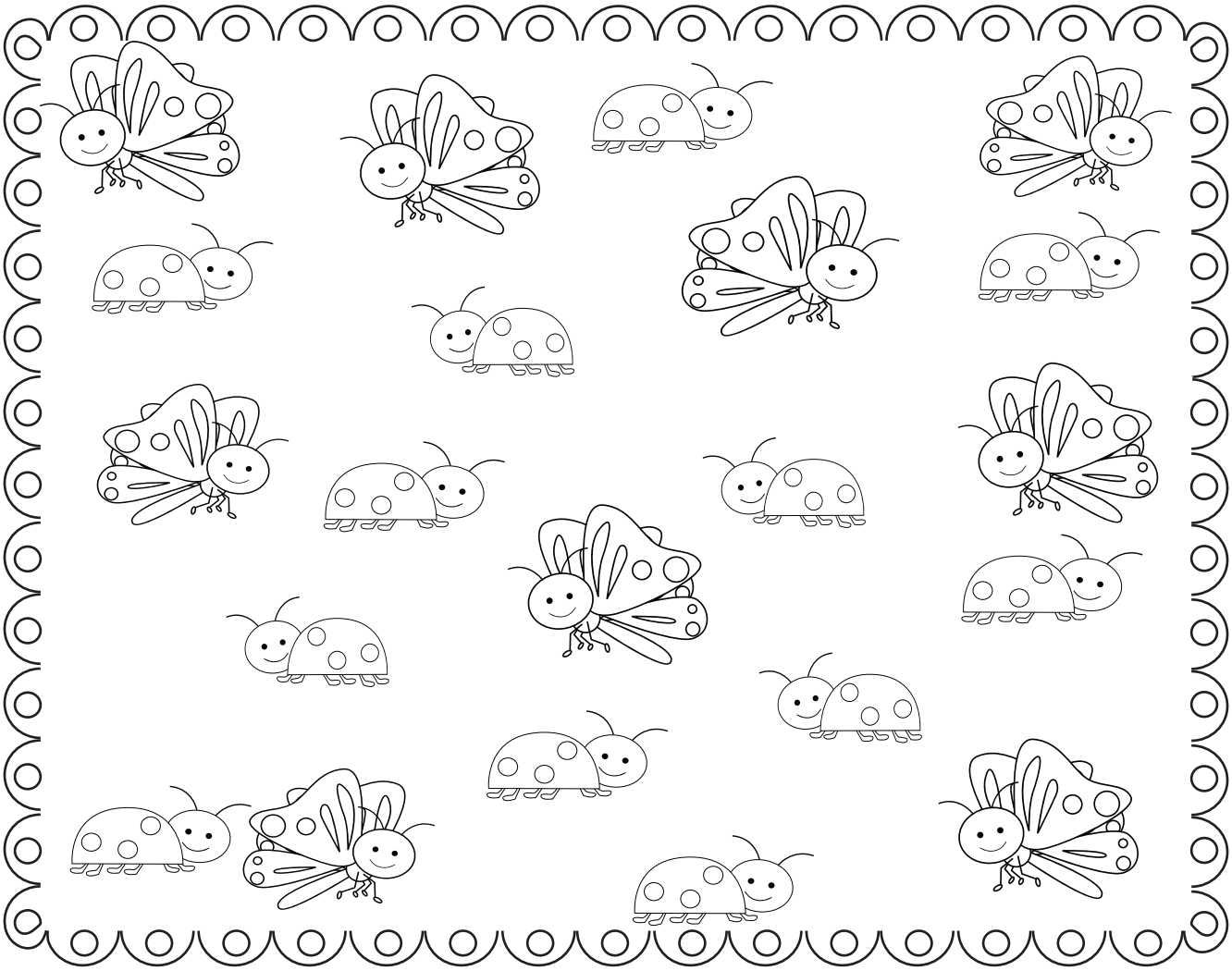

Count the number of bugs. Write the total number of each bug at the bottom.

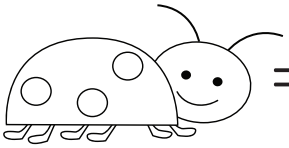 = ☐

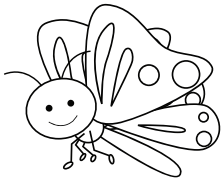 = ☐

Counting Bugs

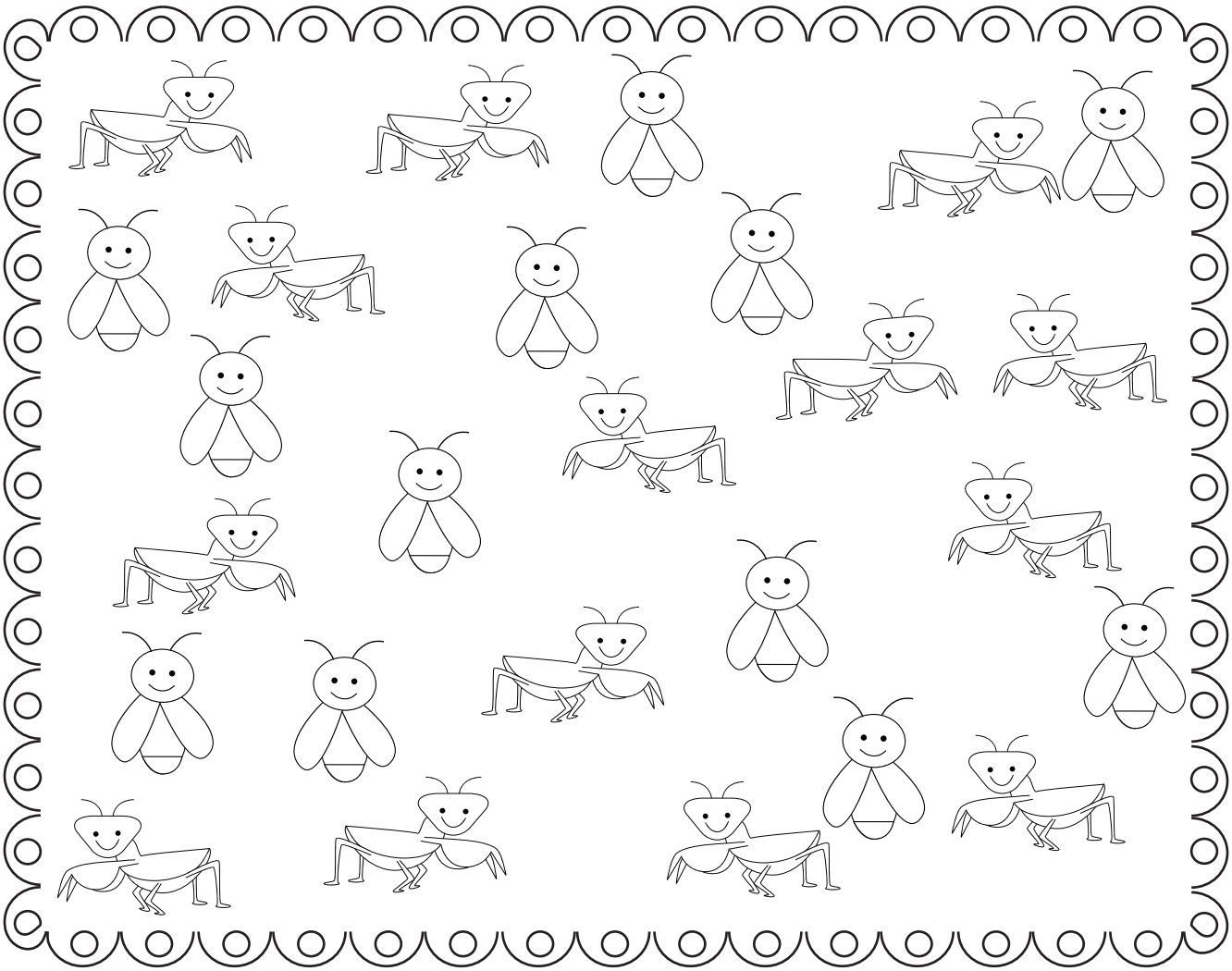

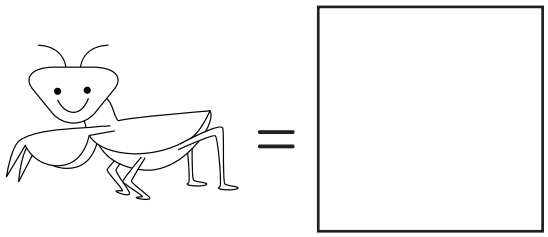

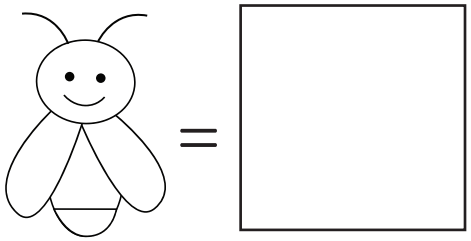

Name_____

Count the number of bugs. Write the total number of each bug at the bottom.

Count and Paste

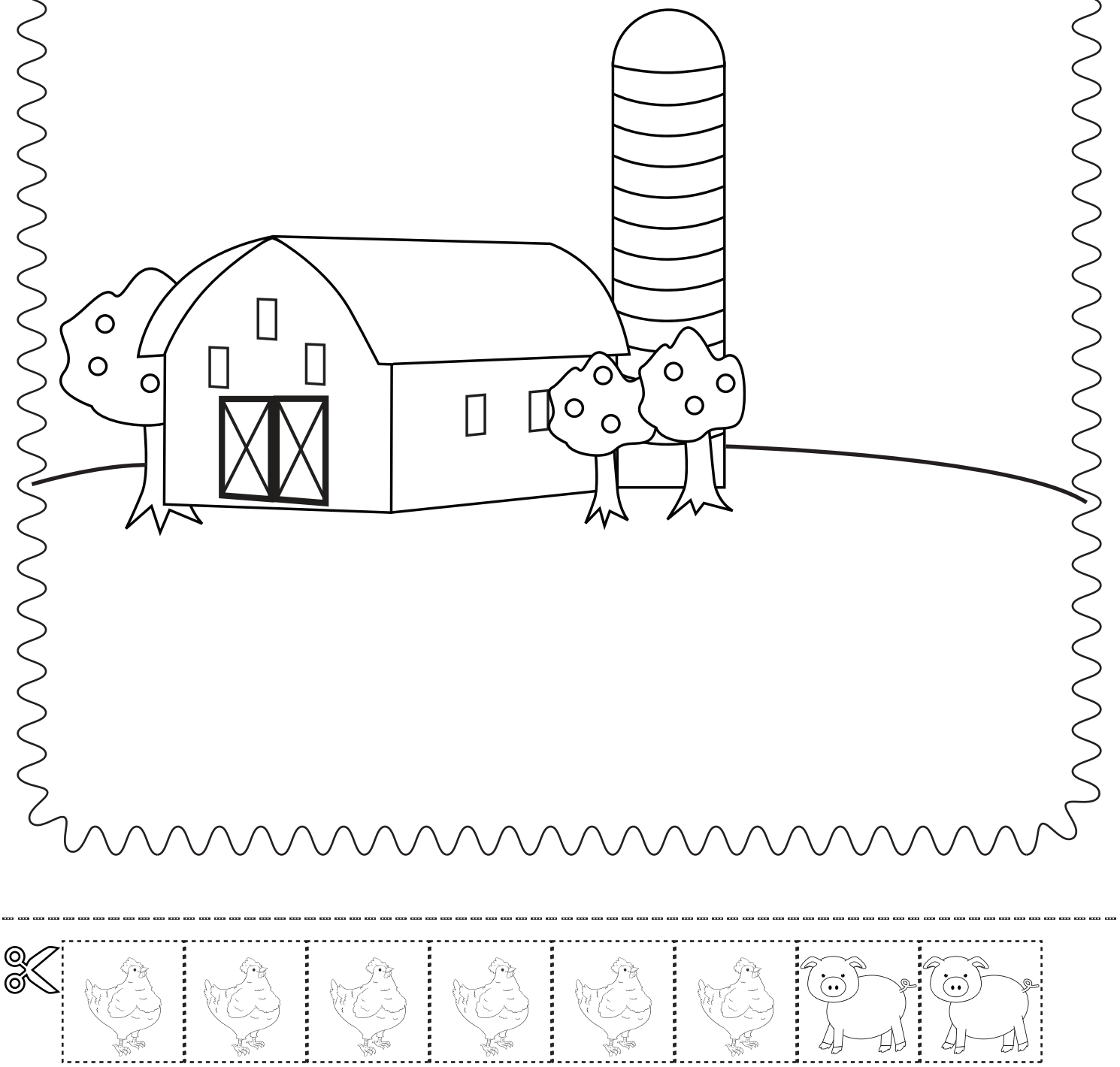

Name_____

Paste 5 chickens and 1 pig on the farm.

Count and Paste

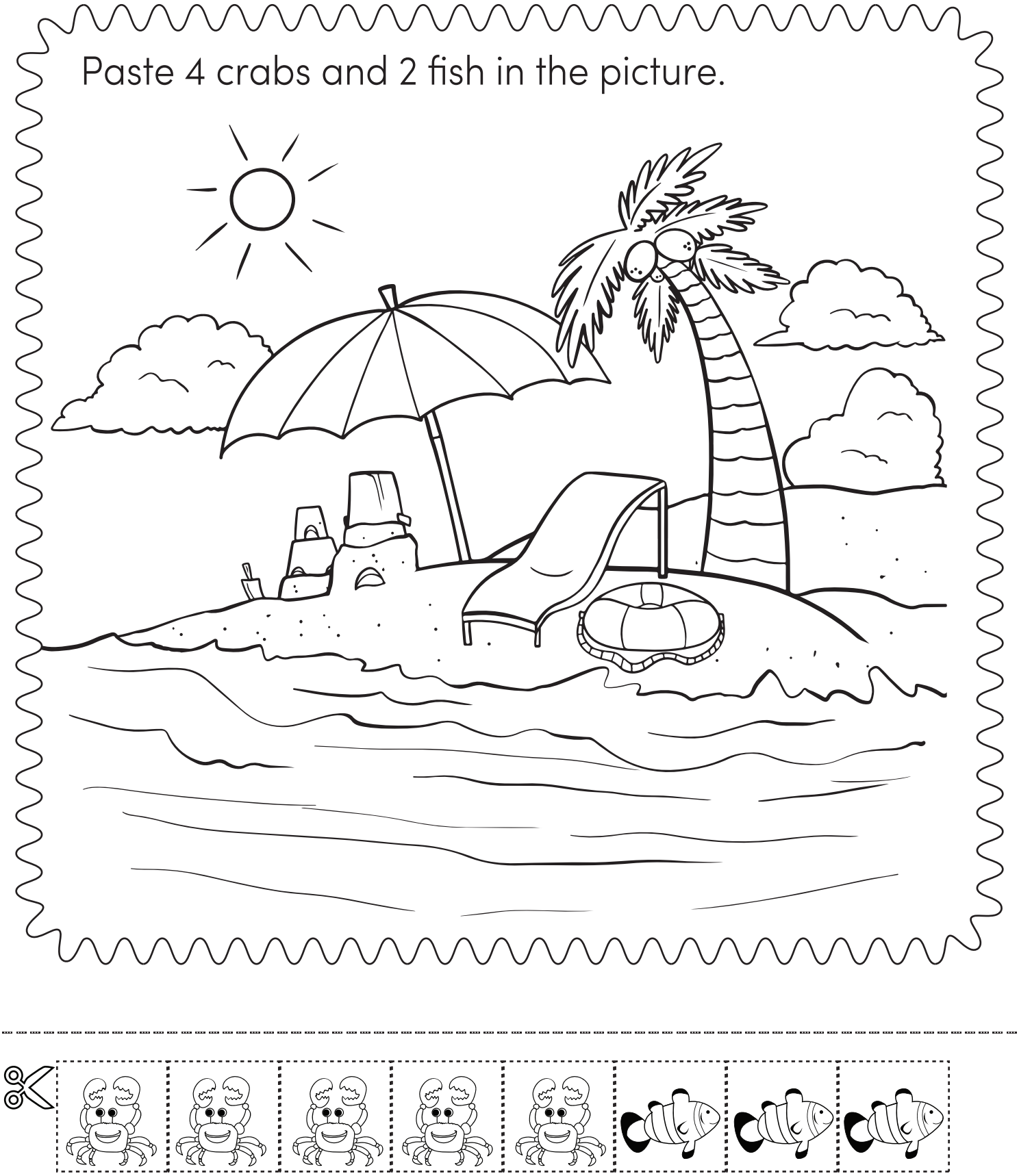

Name_____

Paste 4 crabs and 2 fish in the picture.

Count and Paste

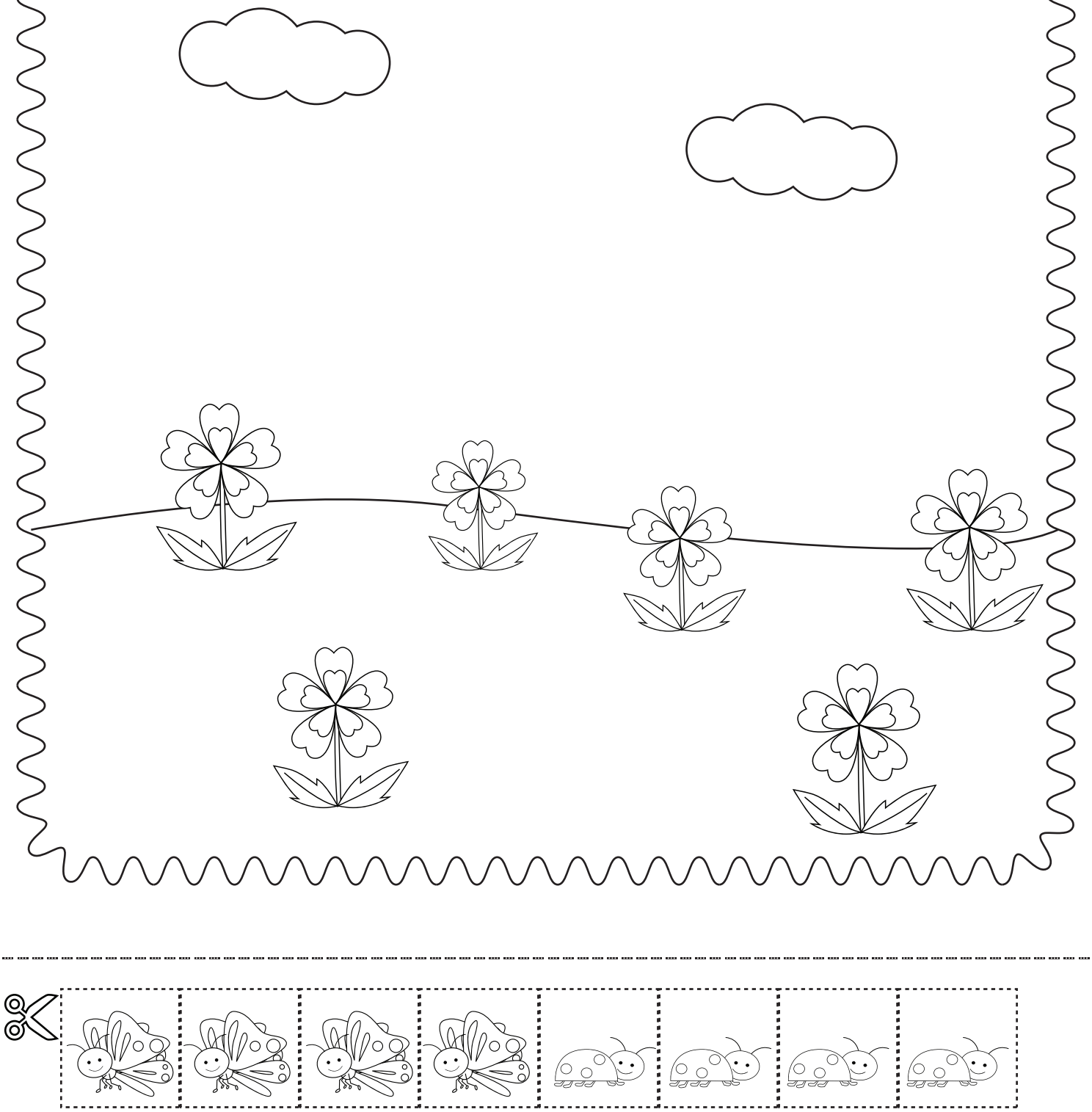

Name_____

Paste 4 butterflies and 3 ladybugs in the picture.

Count and Paste

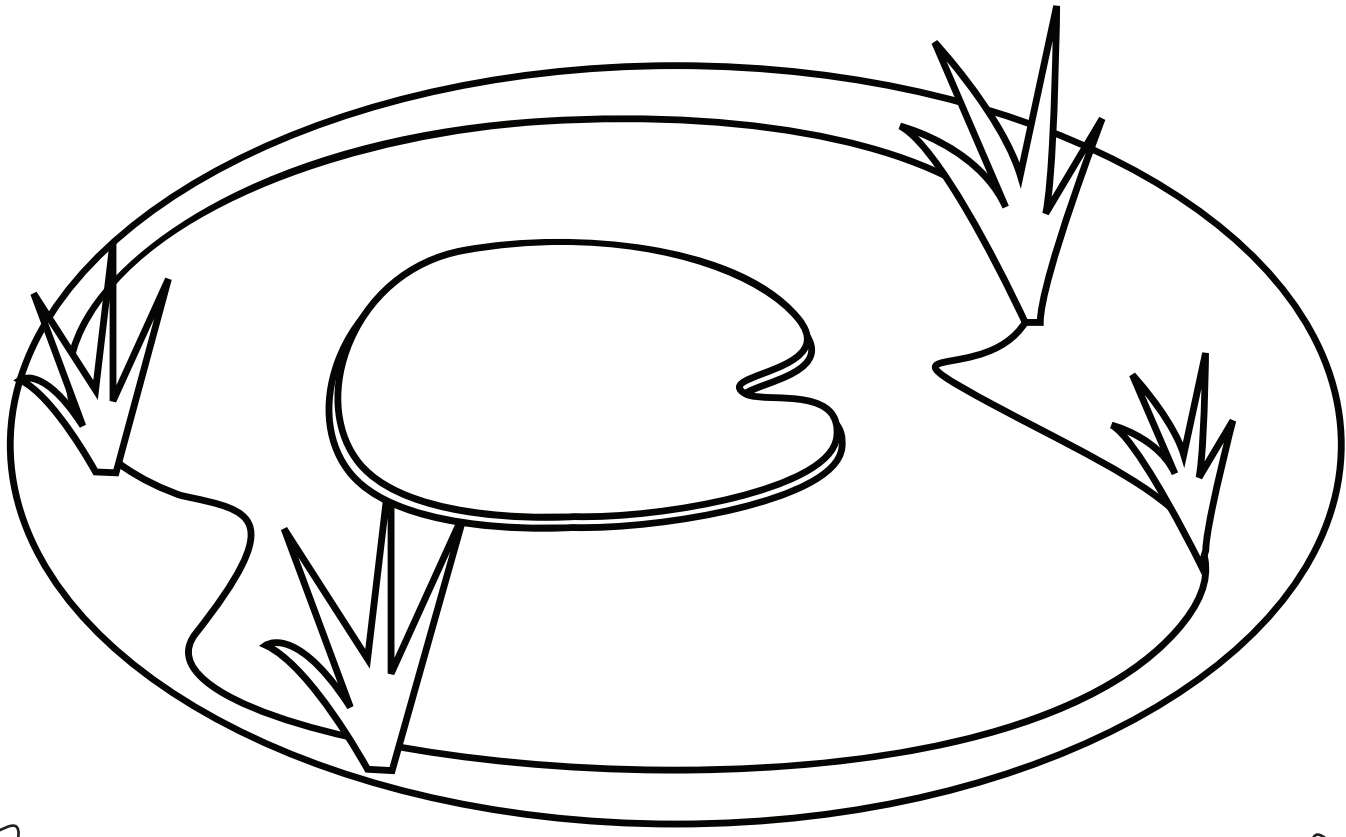

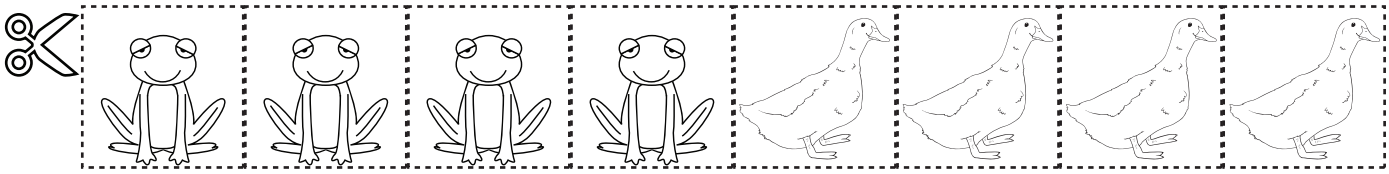

Name_____

Paste 3 frogs and 3 ducks in the picture.

Counting Activity

Name_____

Count the number of images in each row. Trace the numbers inside the boxes at the bottom and cut out the squares. Paste the squares in the box that matches the total amount.

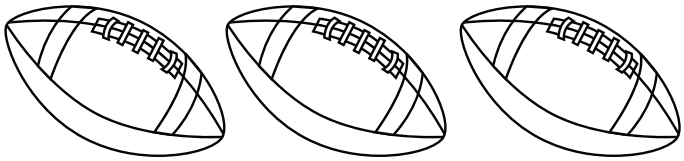	paste here
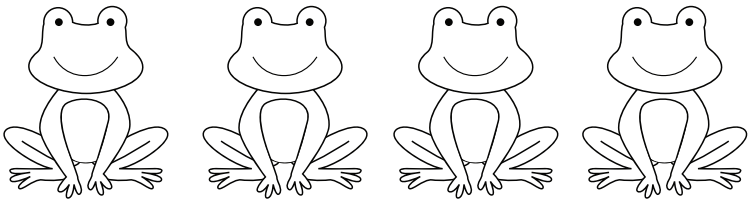	paste here
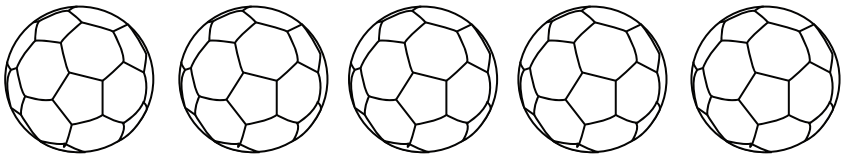	paste here
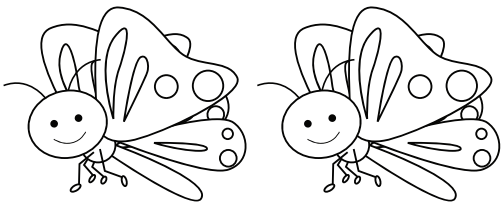	paste here

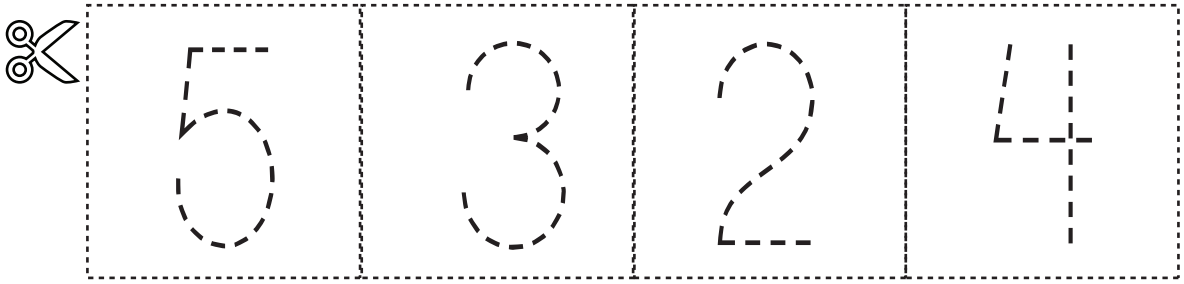

Counting Activity

Name_____

Count the number of images in each row. Trace the numbers inside the boxes at the bottom and cut out the squares. Paste the squares in the box that matches the total amount.

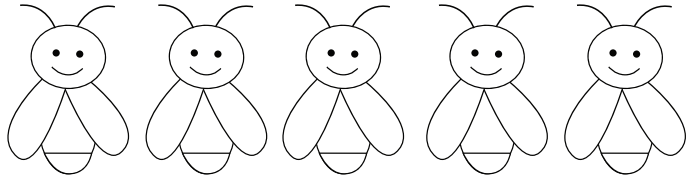	paste here
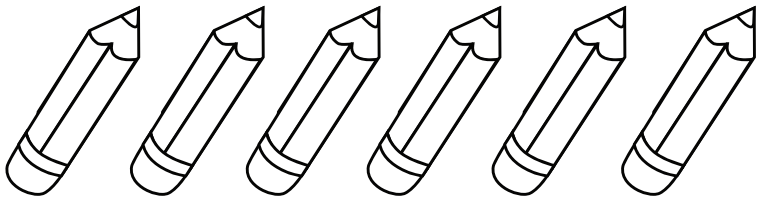	paste here
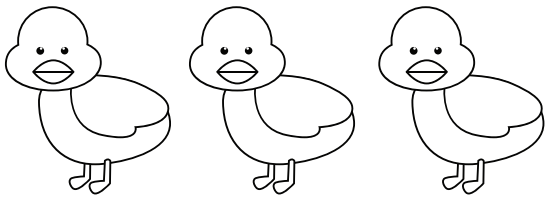	paste here
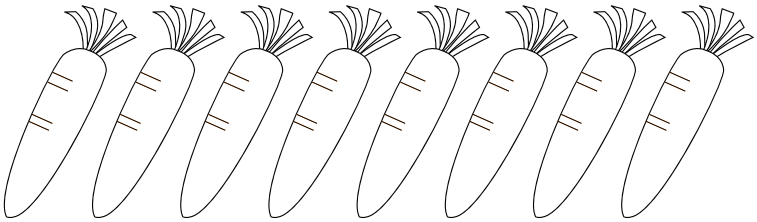	paste here

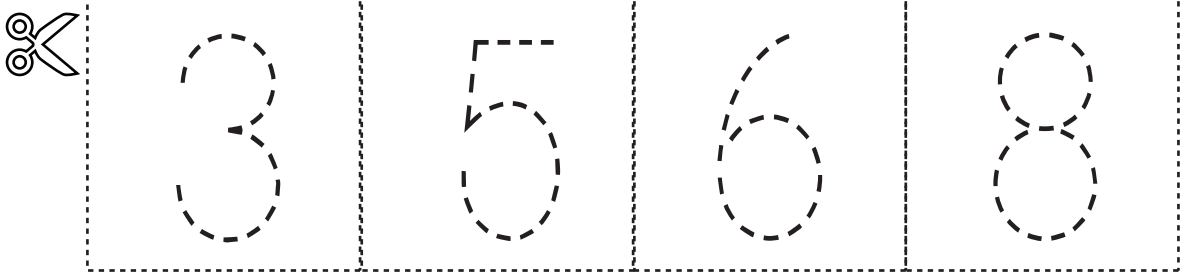

Counting Activity

Name_____

Count the number of images in each row. Trace the numbers inside the boxes at the bottom and cut out the squares. Paste the squares in the box that matches the total amount.

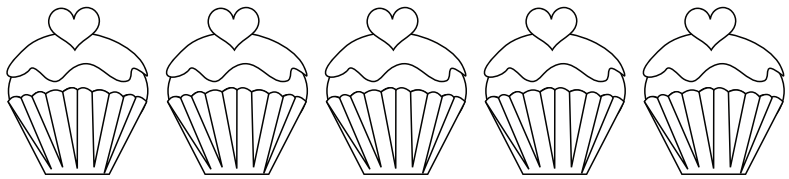	paste here
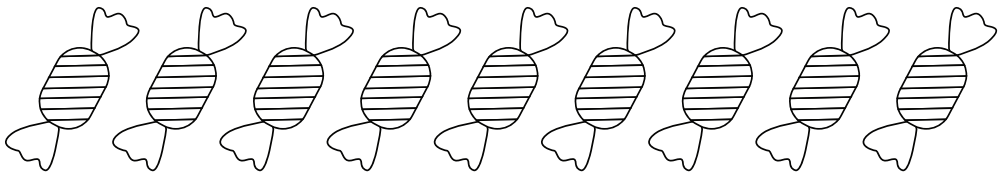	paste here
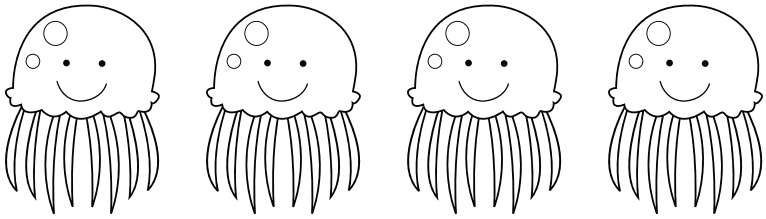	paste here
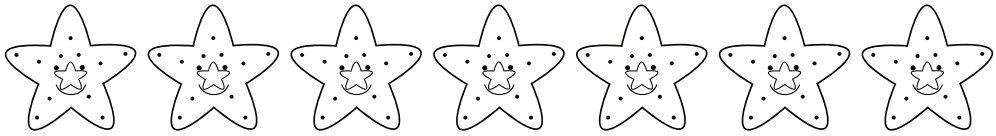	paste here

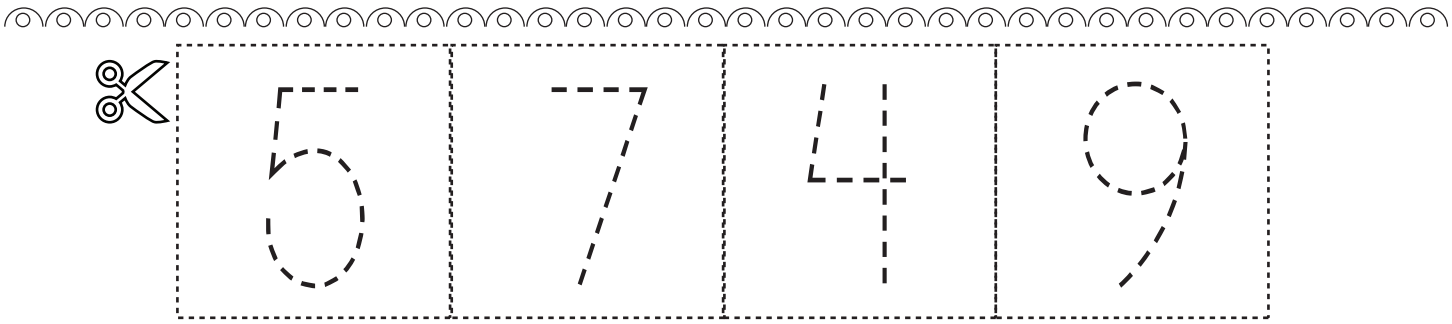

Counting Activity

Name_____

Count the number of stars in each row. Trace the numbers inside the boxes at the bottom and cut out the squares. Paste the squares in the box that matches the total amount.

☆☆☆☆☆☆☆☆ ☆☆☆☆	paste here
☆☆☆☆☆☆☆☆ ☆☆☆☆☆☆☆☆	paste here
☆☆☆☆☆☆☆☆ ☆☆	paste here
☆☆☆☆☆☆☆☆ ☆☆☆☆☆☆	paste here

10	14	16	12

Counting Activity

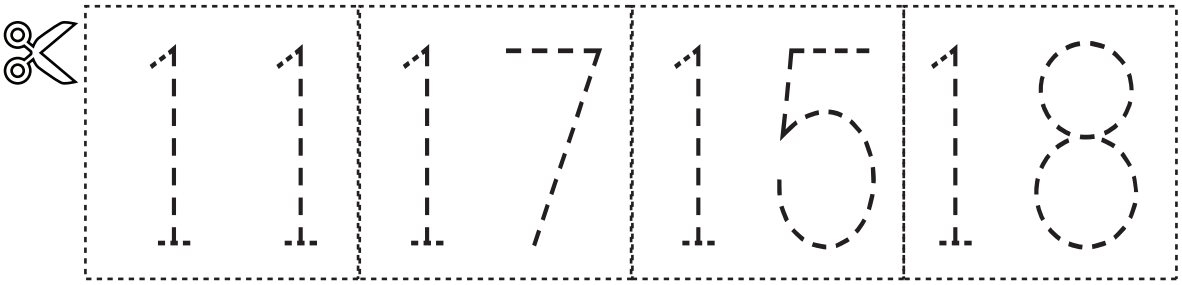

Name_____

Count the number of stars in each row. Trace the numbers inside the boxes at the bottom and cut out the squares. Paste the squares in the box that matches the total amount.

	paste here
	paste here
	paste here
	paste here

Counting Activity

Name_____

Count the number of stars in each row. Trace the numbers inside the boxes at the bottom and cut out the squares. Paste the squares in the box that matches the total amount.

☆☆☆☆☆☆☆☆ ☆☆☆☆☆☆	paste here
☆☆☆☆☆☆☆☆☆☆ ☆☆☆☆☆☆☆☆☆☆	paste here
☆☆☆☆☆☆☆☆ ☆☆☆☆	paste here
☆☆☆☆☆☆☆☆☆☆ ☆☆☆☆☆☆☆☆	paste here

19	12	14	20